NAME: _____

AREA OF MIXED SHAPES

Instructions: Find the area of mixed shapes

a) Each side of the square is 12km	Solution: 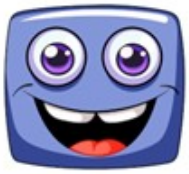
b)The rhombus has the following diagonals: Major diagonal of 14m Minor diagonal of 11m	Solution: 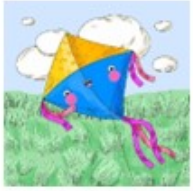
c) The radius of the circle is 15mm	Solution: 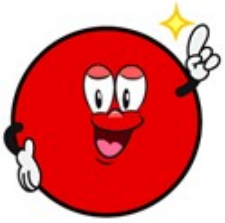

Mixed Figures

HOW DID YOU DO? ☺ 😐 ☹

© 15Worksheets.com