NAME: _____

AREA OF A RECTANGLE

Find the area of each rectangle.

1)

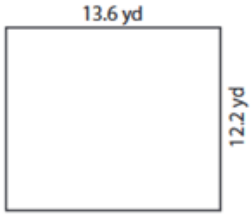

Area = ( )

2)

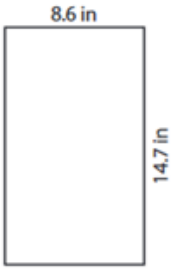

Area = ( )

3)

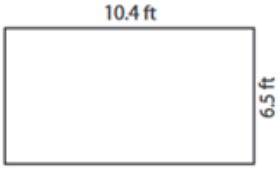

Area = ( )

4)

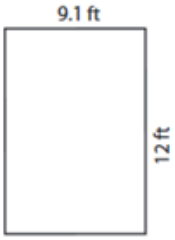

Area = ( )

5)

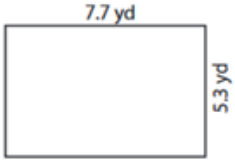

Area = ( )

6)

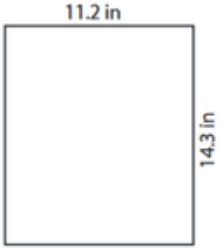

Area = ( )

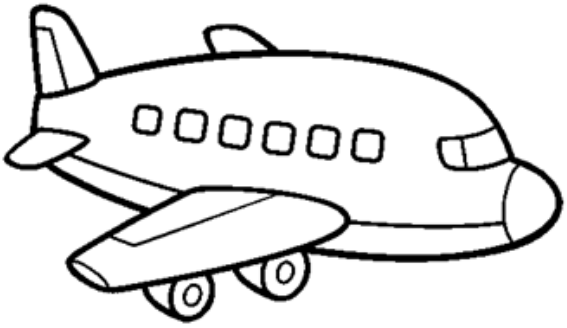

HOW DID YOU DO? ☺ 😐 ☹

© 15Worksheets.com