ANSWERS
AREA OF POLYGONS

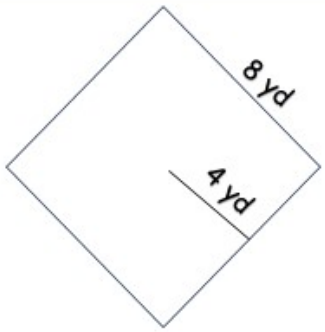

Instructions Complete the mathematical formula according to each polygon to find its area.

Perimeter = ns x sl

32 yd	4	8 yd

Area = $\frac{1}{2}$ x apothem x perimeter

64 yd2	0,5	4 yd	32 yd

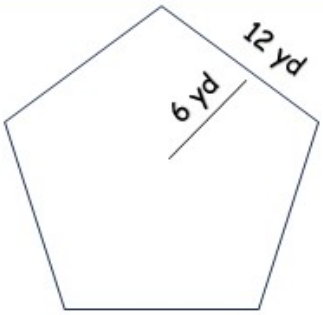

Perimeter = ns x sl

60 yd	5	12 yd

Area = $\frac{1}{2}$ x apothem x perimeter

180 yd2	0,5	6 yd	60 yd

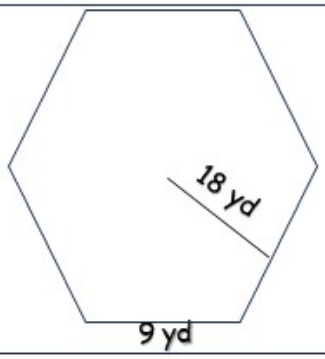

Perimeter = ns x sl

54 yd	6	9 yd

Area = $\frac{1}{2}$ x apothem x perimeter

486 yd2	0,5	18 yd	54 yd

How Did You Do? ☺ 😐 ☹

© 15Worksheets.com