NAME:_____

AREA OF POLYGONS

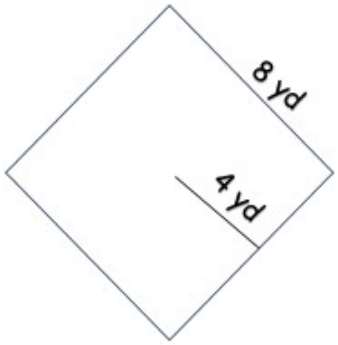

Instructions Complete the mathematical formula according to each polygon to find its area.

Perimeter = ns x sl

[ ] [ ] [ ]

Area = $\frac{1}{2}$ x apothem x perimeter

[ ] [ ] [ ] [ ]

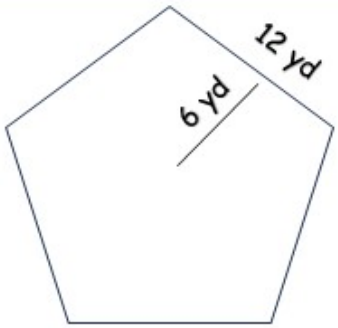

Perimeter = ns x sl

[ ] [ ] [ ]

Area = $\frac{1}{2}$ x apothem x perimeter

[ ] [ ] [ ] [ ]

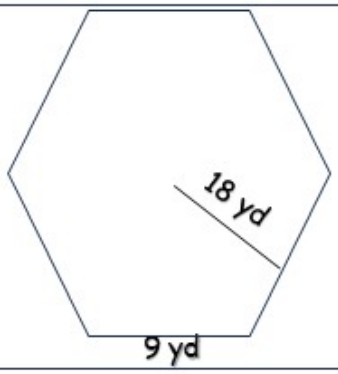

Perimeter = ns x sl

[ ] [ ] [ ]

Area = $\frac{1}{2}$ x apothem x perimeter

[ ] [ ] [ ] [ ]

HOW DID YOU DO? ☺ 😐 ☹

© 15Worksheets.com