Name _____

ANSWERS

PERIMETER OF QUADRILATERALS

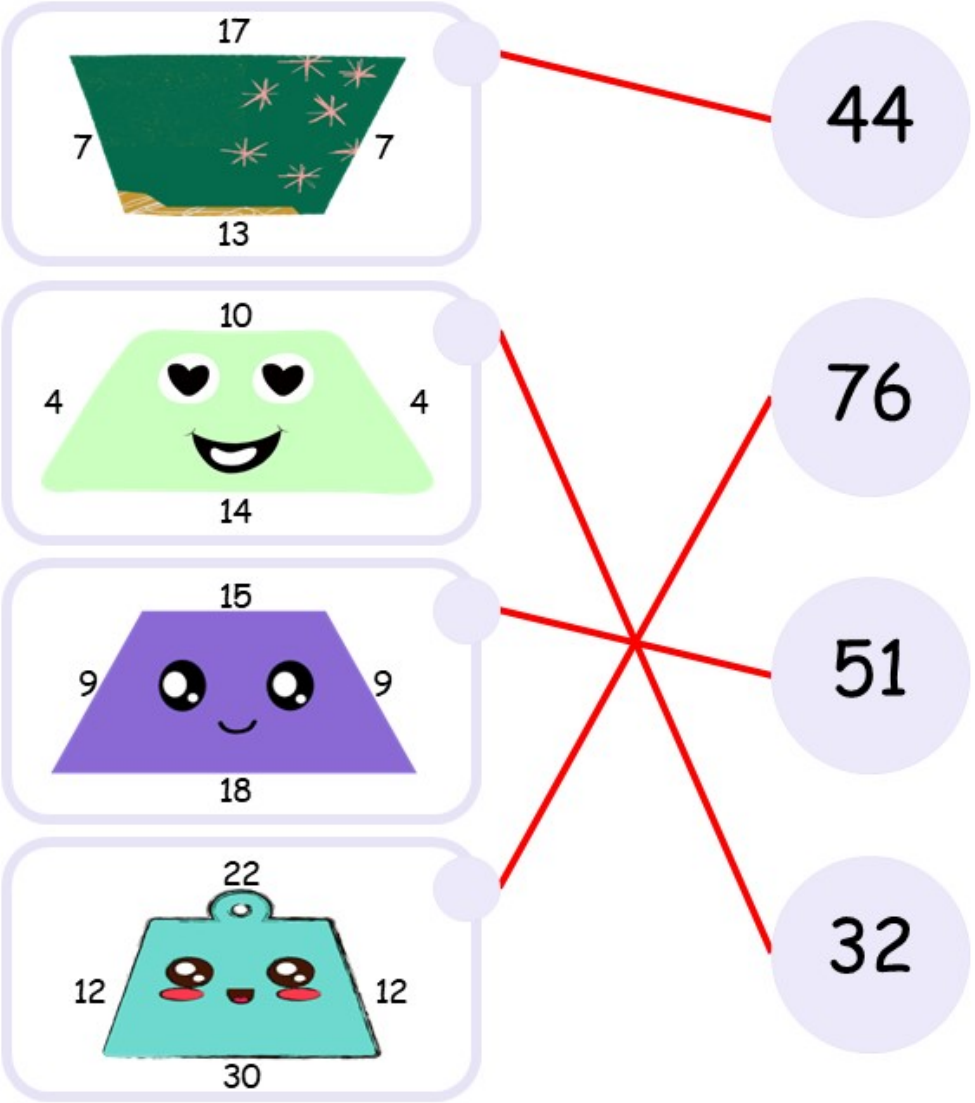

Instructions: Calculate the perimeter of the following trapezoids, and with a line join the figure with the answer.

How Did You Do? ☺ 😐 ☹

© 15Worksheets.com