Name _____

ANSWERS

PERIMETER OF QUADRILATERALS

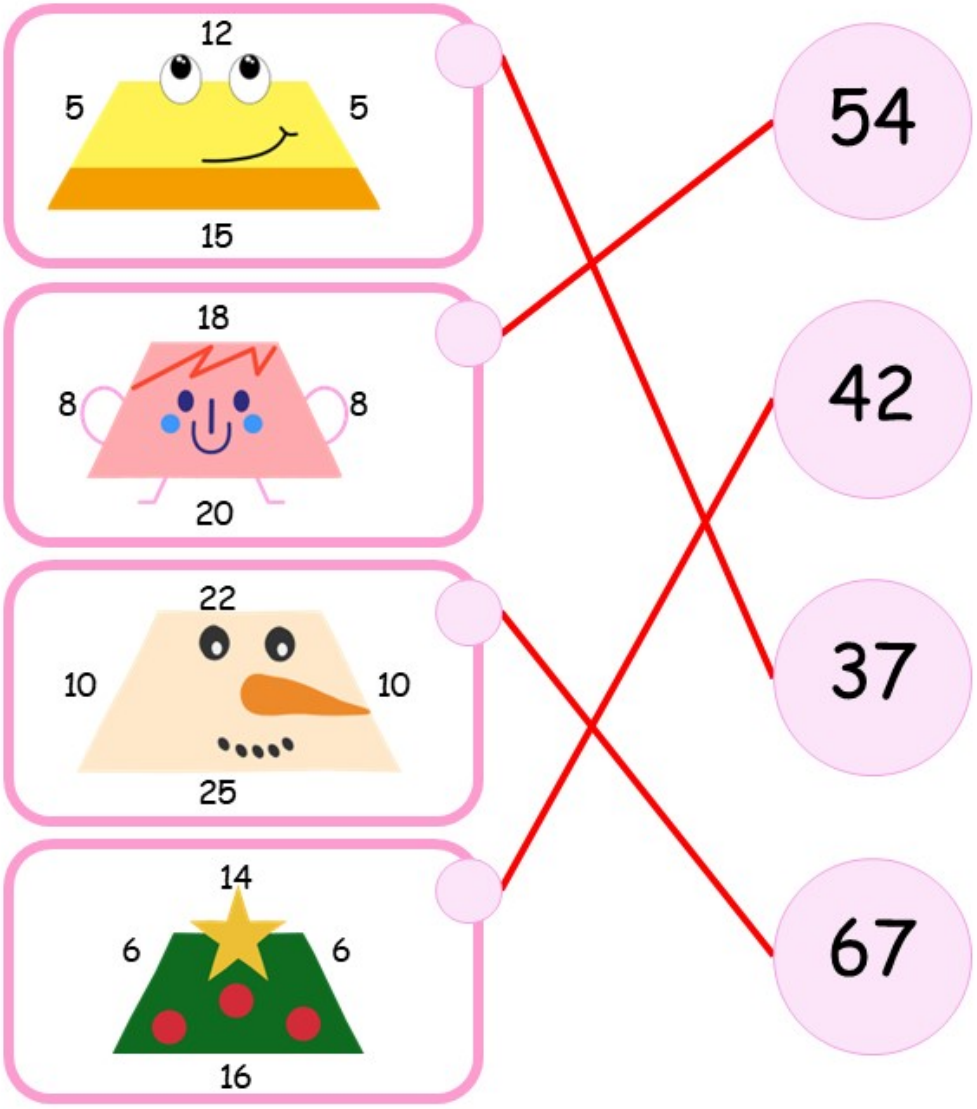

Instructions: Calculate the perimeter of the following trapezoids, and with a line join the figure with the answer.

HOW DID YOU DO? ☺ 😐 ☹