Name _____

NAME: _____

PERIMETER OF QUADRILATERALS

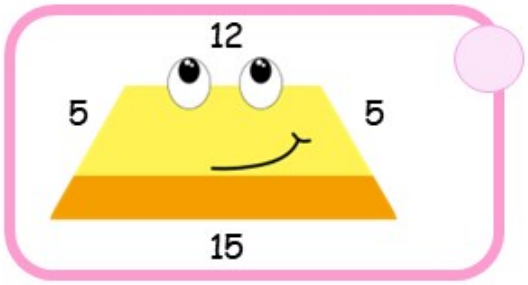

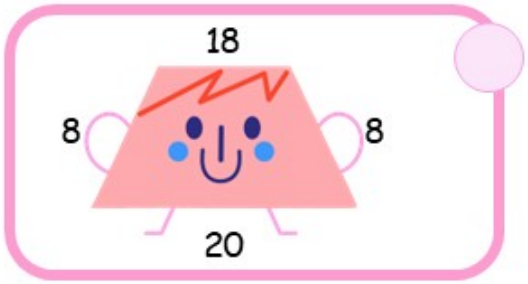

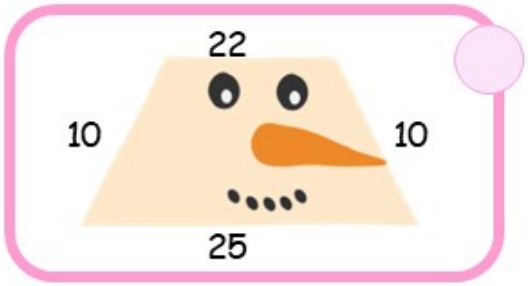

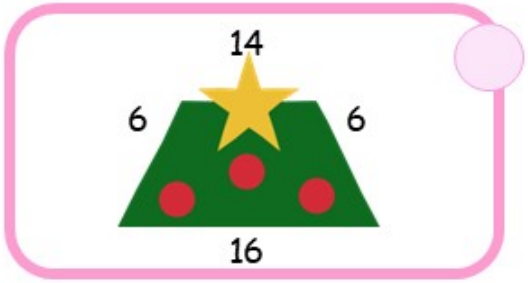

Instructions: Calculate the perimeter of the following trapezoids, and with a line join the figure with the answer.

54

42

37

67

HOW DID YOU DO? ☺ 😐 ☹

© 15Worksheets.com