Name _____

NAME: _____

USING SHAPES TO REPRESENT THE RATIO

Instructions: Find the solution to each problem

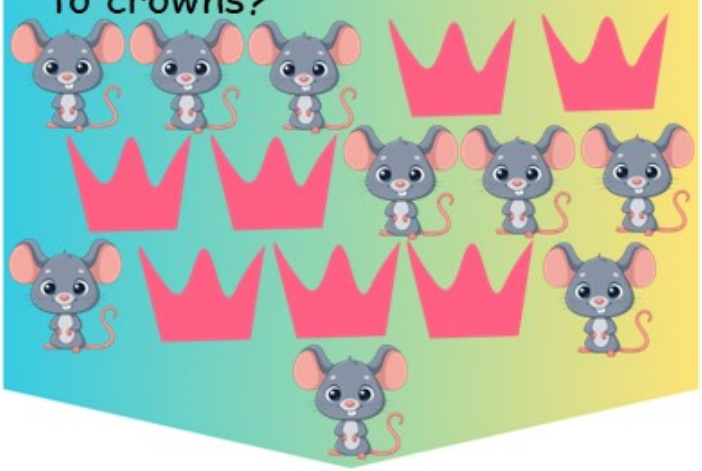

What is the ratio of mouses to crowns?

Answer

(|)

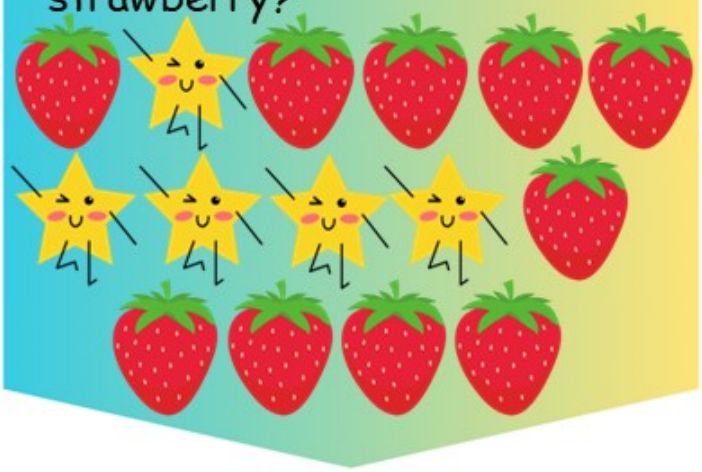

What is the ratio of stars to strawberry?

Answer

(|)

HOW DID YOU DO? ☺ 😐 ☹

© 15Worksheets.com