NAME: _____

ADDING DOUBLES

Count and complete each double operation.

1

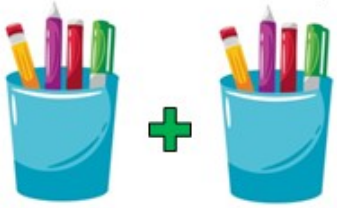

___ + ___ = ___

2

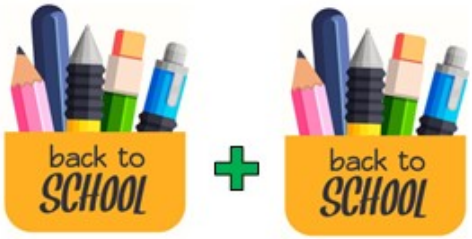

___ + ___ = ___

3

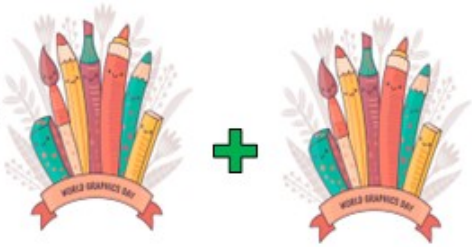

___ + ___ = ___

4

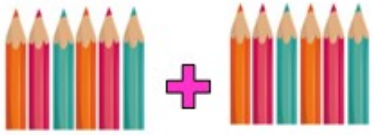

___ + ___ = ___

5

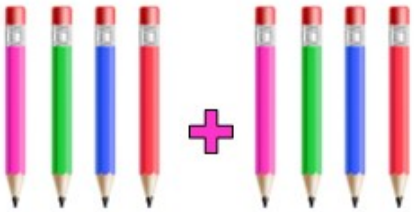

___ + ___ = ___

6

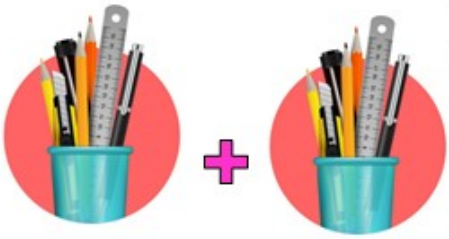

___ + ___ = ___

HOW DID YOU DO? ☺ 😐 ☹

© 15Worksheets.com