Name _____

Decimal Partitioning

Complete the part-whole model using the number given below.

1)

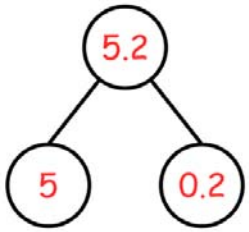

5, 0.2, 5.2

2)

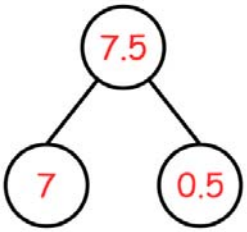

7, 0.5, 7.5

3)

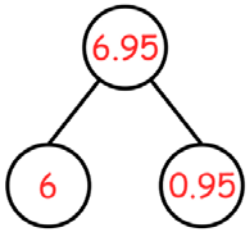

0.95, 6.95, 6

4)

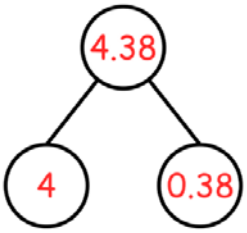

4, 4.38, 0.38

5)

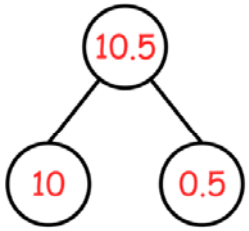

10, 10.5, 0.5

6)

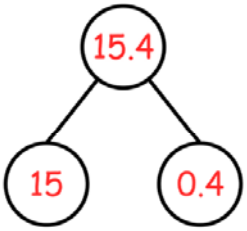

15, 15.4, 0.4

7)

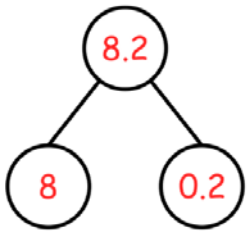

8, 8.2, 0.2

8)

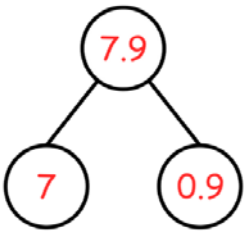

0.9, 7.9, 7

© 15Worksheets.com