Name _____

Subtraction Sentence

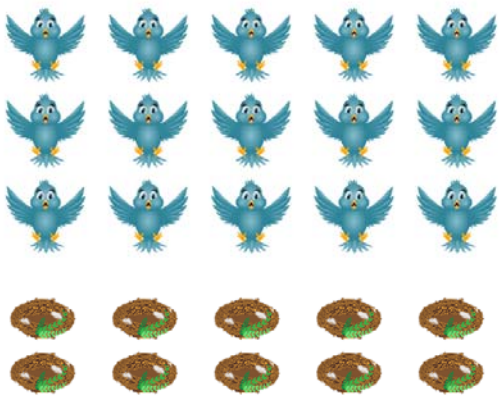

There are 15 birds and some nests. How many more nests do we need so that each bird have their own nest? Write the subtraction sentence.

15 - 10 = 5

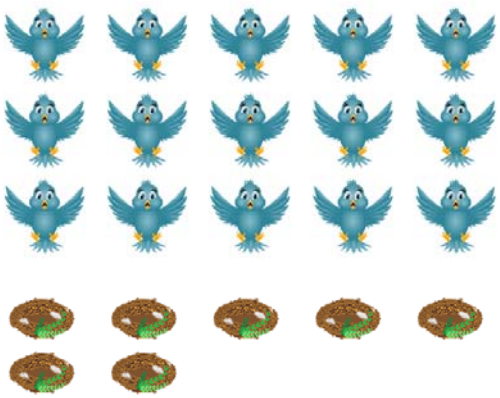

15 - 7 = 8

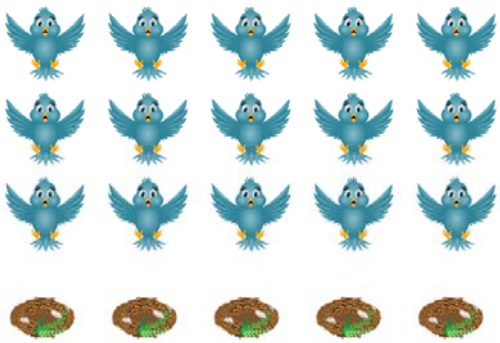

15 - 5 = 10

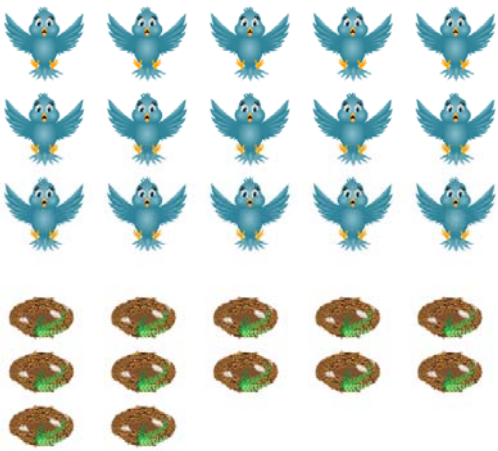

15 - 12 = 3

© 15Worksheets.com