ANSWERS

ADDING DOUBLES

Count and complete each double operation.

A 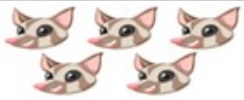	+	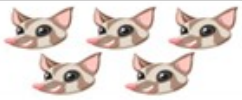
5 + 5 = 10		

B 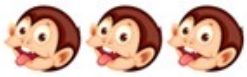	+	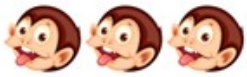
3 + 3 = 6		

C 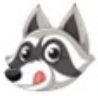	+	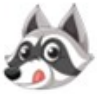
1 + 1 = 2		

D 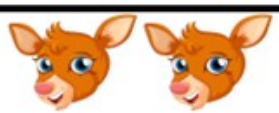	+	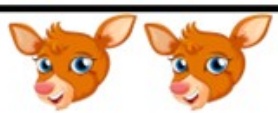
2 + 2 = 4		

How Did You Do? ☺ 😐 ☹

© 15Worksheets.com