Name _____

NAME: _____

TRIPLE BAR GRAPH

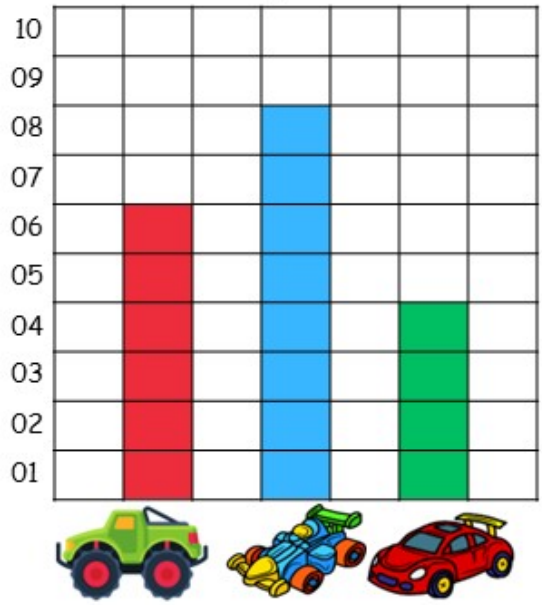

Read the bar graphs, count the squares, and write down how many elements there are of each type.

Cars	How many?
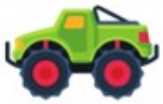	
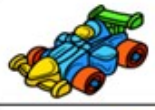	
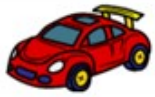	

Cars	How many?
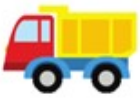	
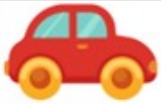	
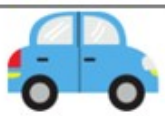	

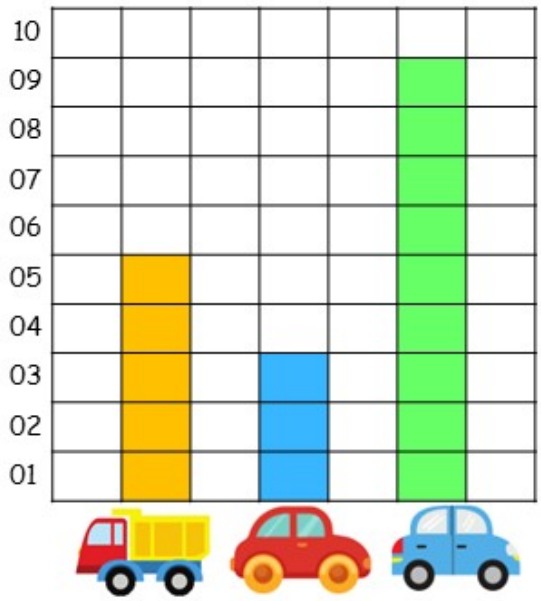

HOW DID YOU DO? ☺ 😐 ☹

© 15Worksheets.com