Name _____

Subtraction Sentence

Some candies are taken away.
Write the subtraction sentence in the box and answer it.

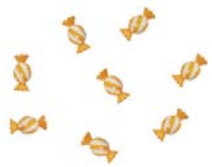	-	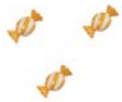	8 - 4 = 4
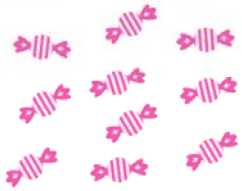	-	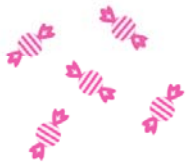	10 - 5 = 5
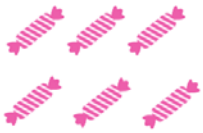	-	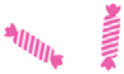	6 - 4 = 2
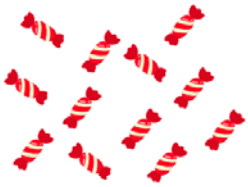	-	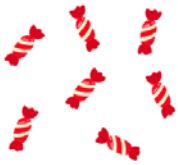	12 - 7 = 5
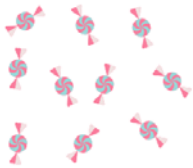	-	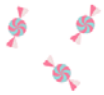	10 - 3 = 7
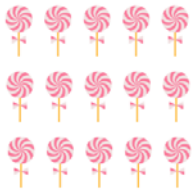	-	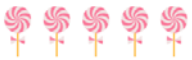	15 - 5 = 10

© 15Worksheets.com