NAME: _____

ADDING DOUBLES

Count the jungle animals and complete each double operation.
Color them.

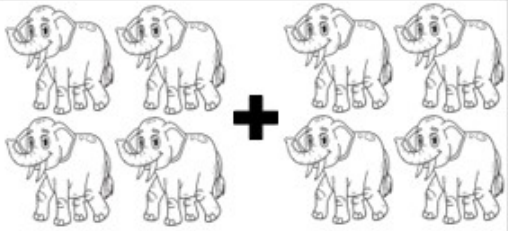

4 + 4 = ____

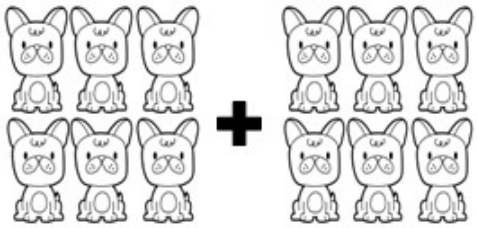

6 + 6 = ____

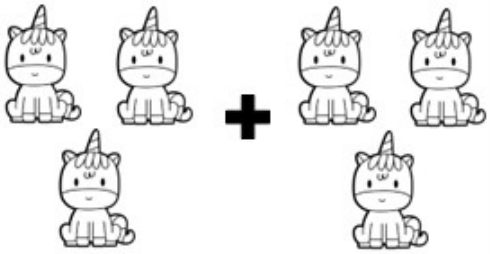

3 + 3 = ____

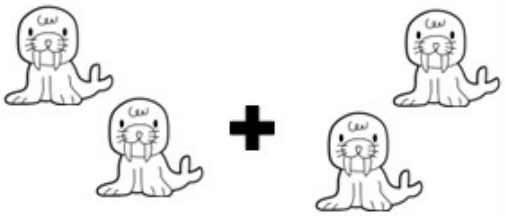

2 + 2 = ____

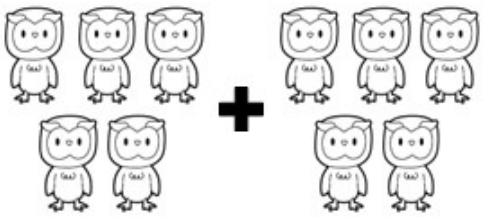

5 + 5 = ____

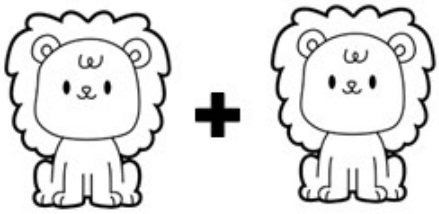

1 + 1 = ____

HOW DID YOU DO? ☺ 😐 ☹

© 15Worksheets.com