Name _____

ANSWERS

TRIPLE BAR GRAPH

Read the bar graphs, count the squares, and write down how many elements there are of each type.

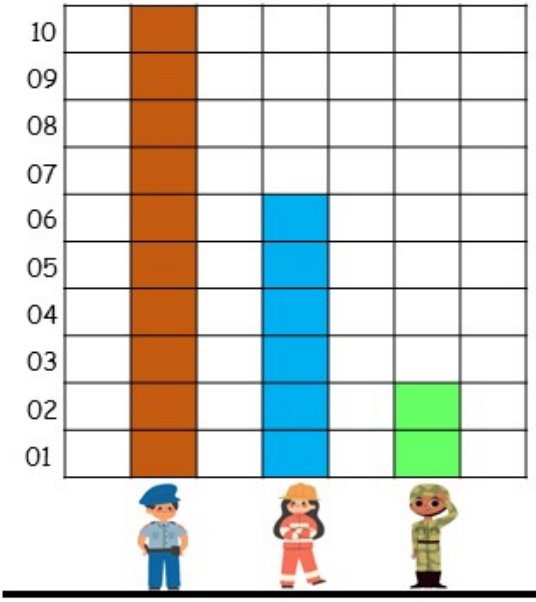

Professions	How many?
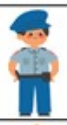	10
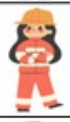	6
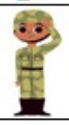	2

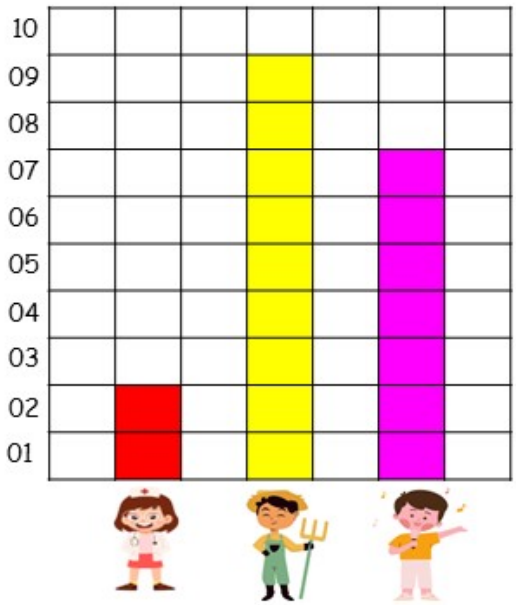

Professions	How many?
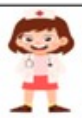	2
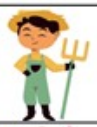	9
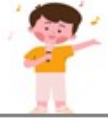	7

How Did You Do? ☺ 😐 ☹

© 15Worksheets.com