Name _____

Decimal Partitioning

Use the place value counters to the find the sum.

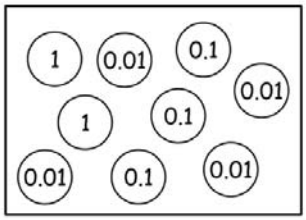

+

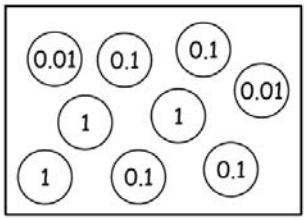

= 5.76

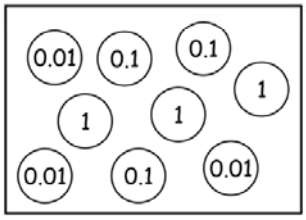

+

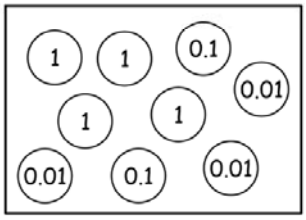

= 7.56

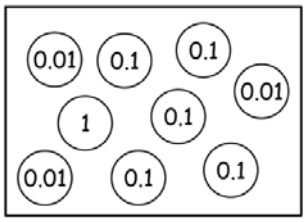

+

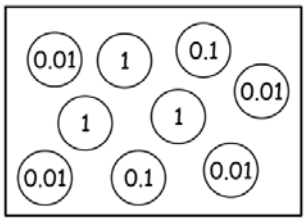

= 4.77

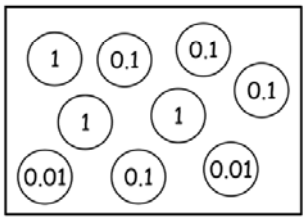

+

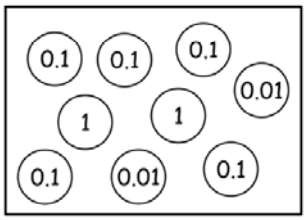

= 5.94

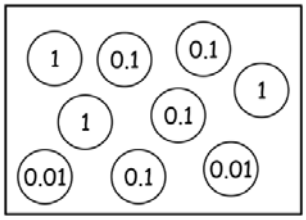

+

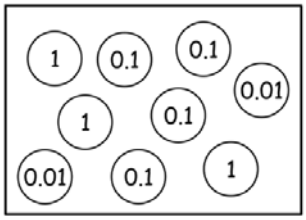

= 6.74

© 15Worksheets.com