Name _____

Estimate and Count

Estimate the number of objects in each box.

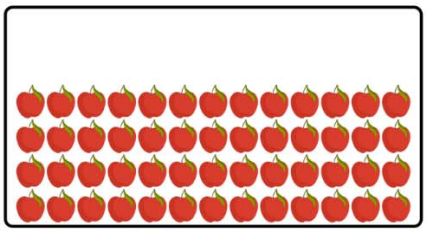

about 60 apples

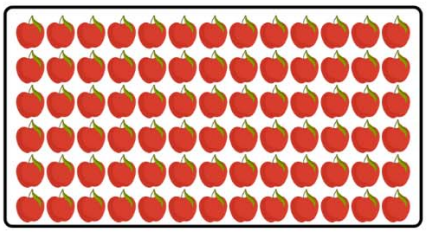

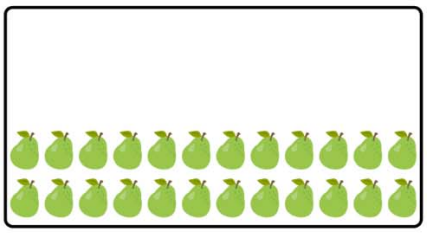

about 20 pears

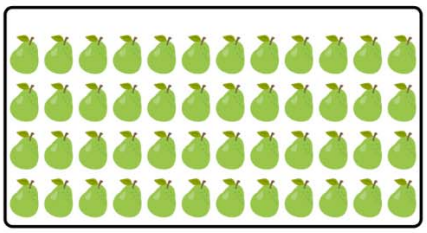

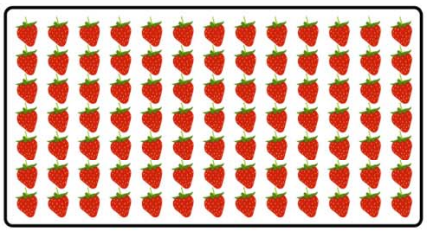

about 70 strawberries

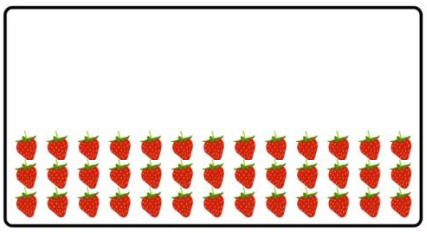

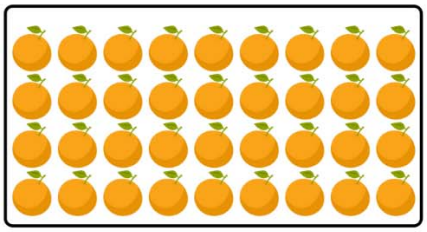

about 40 oranges

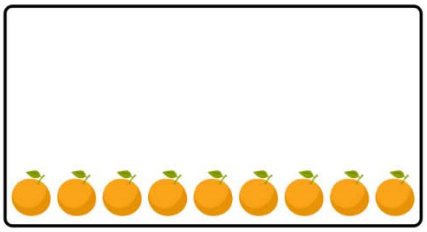

© 15Worksheets.com