Name _____

Consecutive Numbers

Complete the consecutive numbers chain by using the given clue.

1)

2	3	4	5	6
Prime Number	Prime Number	Square Number	Prime Number	Multiple of 3

2)

25	26	27	28	29
Square Number	Not Prime	Cube Number	Not Prime	Prime Number

3)

8	9	10	11	12
Cube Number	Square Number	Not Prime	Prime Number	Multiple of 6

4)

16	17	18	19	20
Square Number	Prime Number	Not Prime	Prime Number	Factor of 100

5)

54	55	56	57	58
Multiple of 6	Multiple of 5	Multiple of 4	Multiple of 3	Multiple of 2

© 15Worksheets.com