Name _____

Estimate and Count

Estimate the length of ice cream scoops to nearest 10.

1 scoop 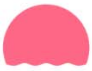 = 4cm

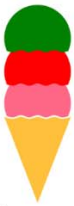

Estimate: _____

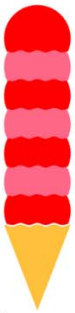

Estimate: _____

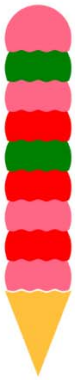

Estimate: _____

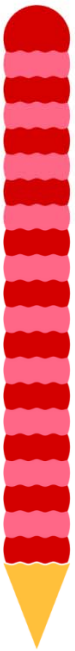

Estimate: _____

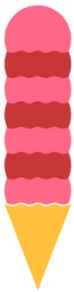

Estimate: _____

© 15Worksheets.com