Name _____

NAME: _____

TRIPLE BAR GRAPH

Read the bar graphs, count the squares, and write down how many elements there are of each type.

Bread	How many?
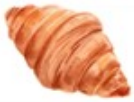	
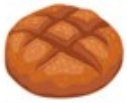	
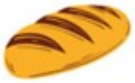	

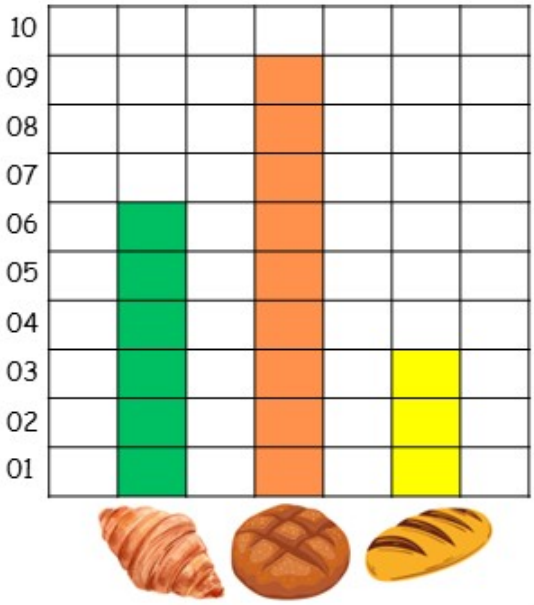

Bread	How many?
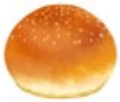	
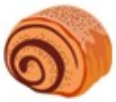	
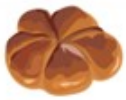	

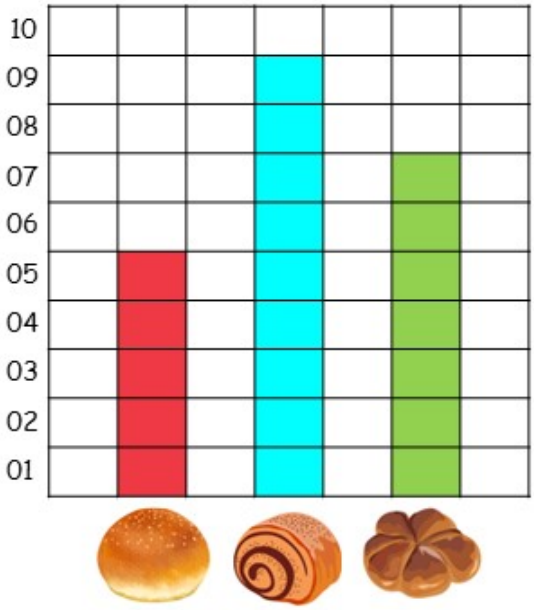

HOW DID YOU DO? ☺ 😐 ☹

© 15Worksheets.com