Name _____

Properties of Multiplication

By using the distributive property of multiplication.
Fill in the equation for the given array.

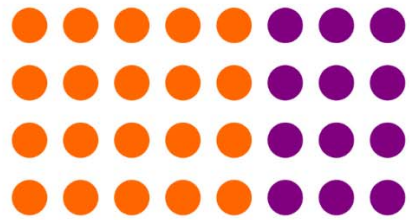

_____ + _____ = _____

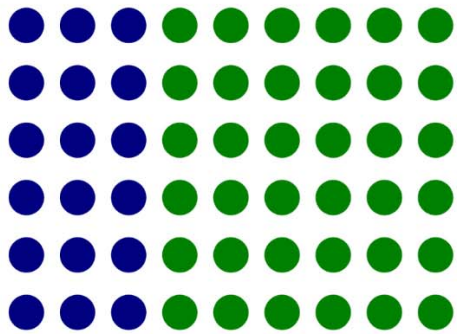

_____ + _____ = _____

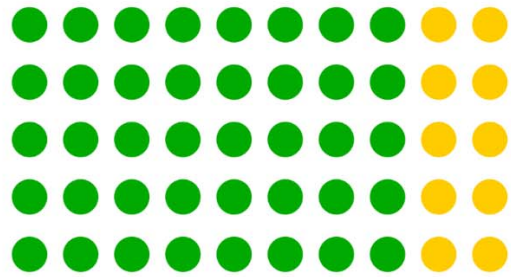

_____ + _____ = _____

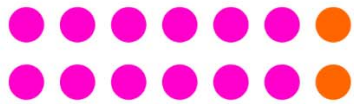

_____ + _____ = _____

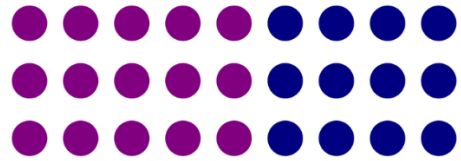

_____ + _____ = _____

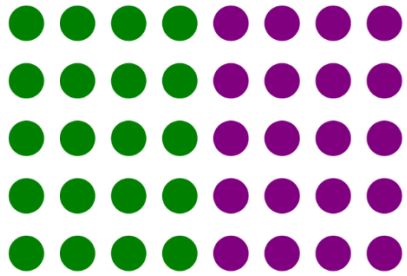

_____ + _____ = _____

© 15Worksheets.com