Name _____

ANSWERS

WORKSHEET 6 - TIME TO THE QUARTER HOUR

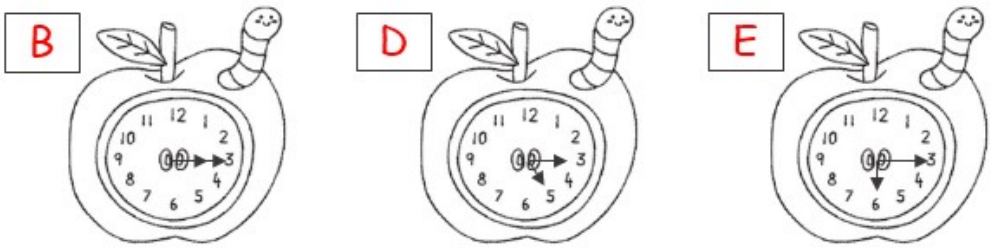

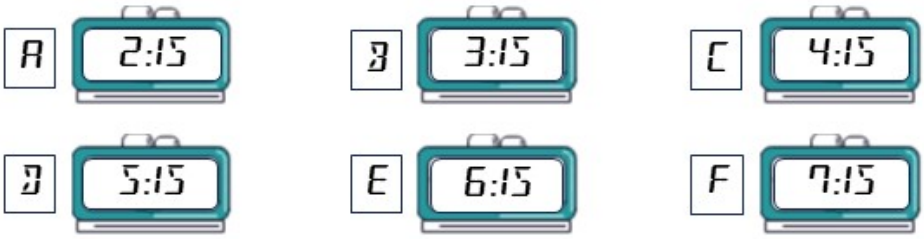

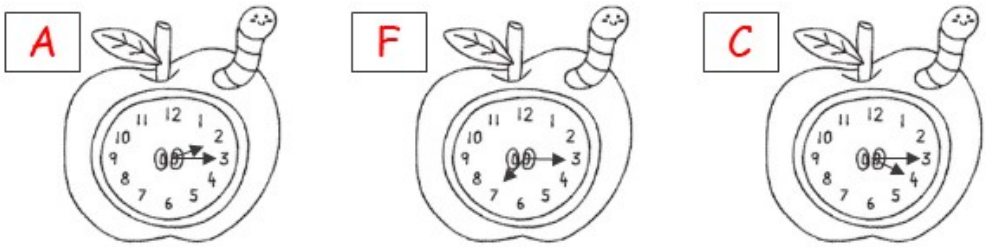

Read the time indicated by each analog clock and write the letter of the digital clock that corresponds to it. Color when finished.

How Did You Do? ☺ 😐 ☹

© 15Worksheets.com