NAME: _____

2D SHAPES WORKSHEET

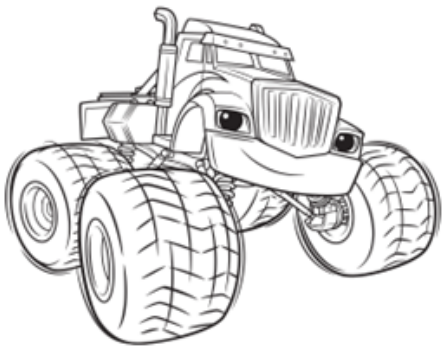

Count the sides on each shape and dab or color the matching numeral.

	Draw Shapes	Name of Shape	Vertices	Sides
		circle		
		triangle		
		square		
		rectangle		
		hexagon		

HOW DID YOU DO? ☺ 😐 ☹

© 15Worksheets.com