Name _____

Congruent Shapes

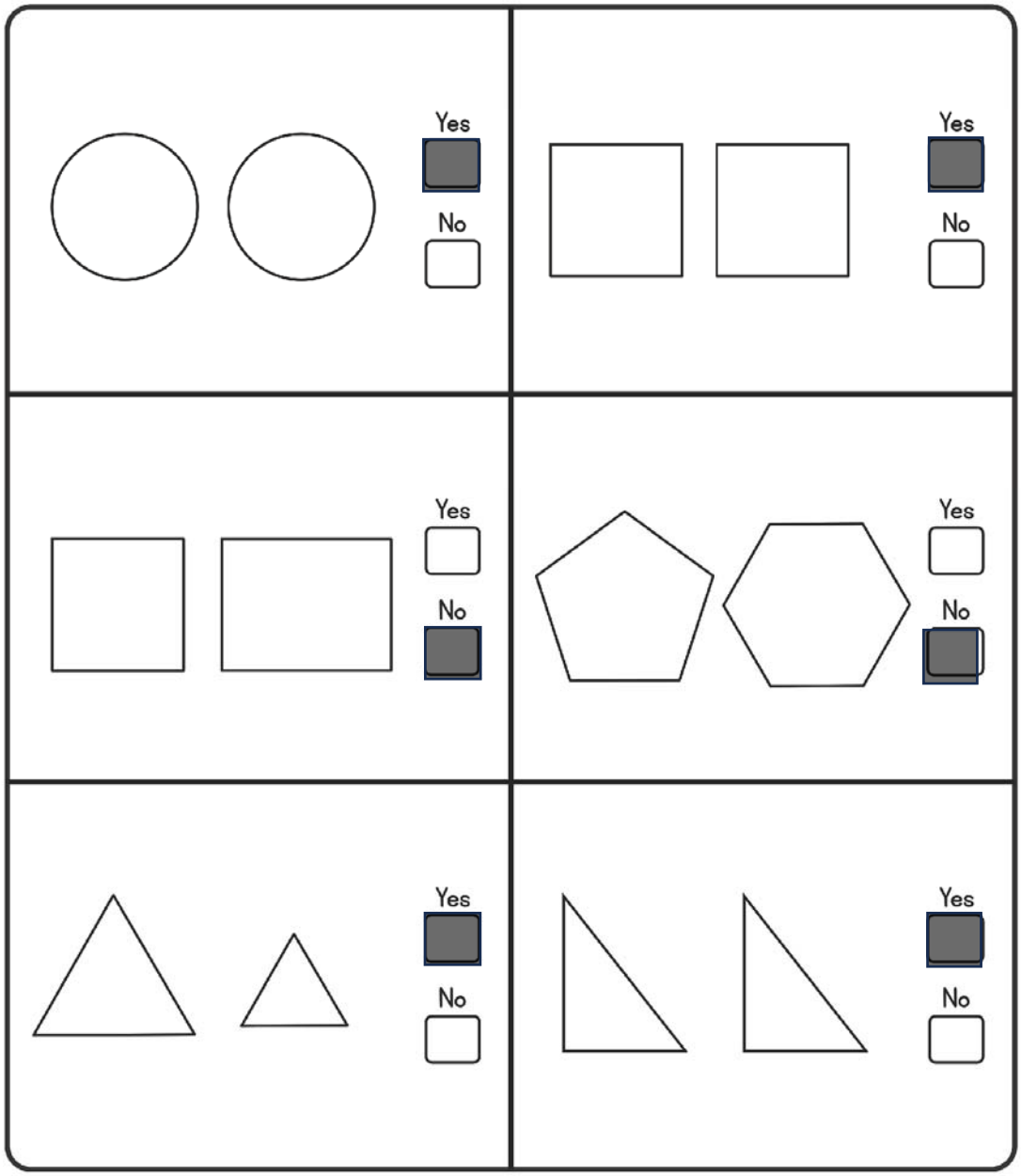

In each box, decide if the pair of shapes are congruent.

© 15Worksheets.com