Name _____

Reading Spring Scales (Grams) Answer Key

Read each spring scale and write the correct mass in grams.

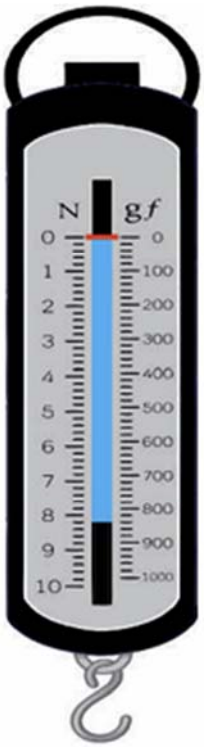

850 g

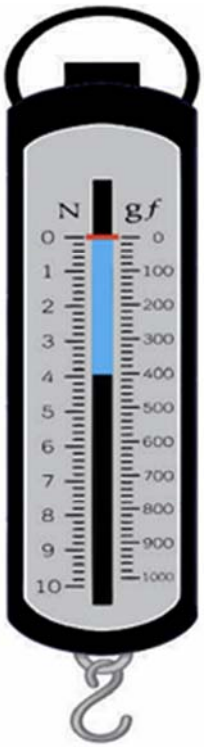

400 g

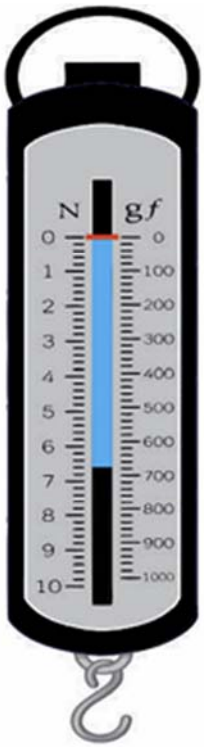

680 g

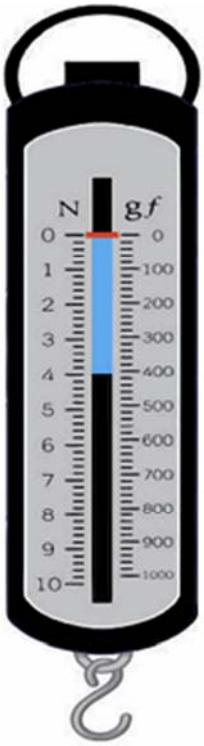

400 g

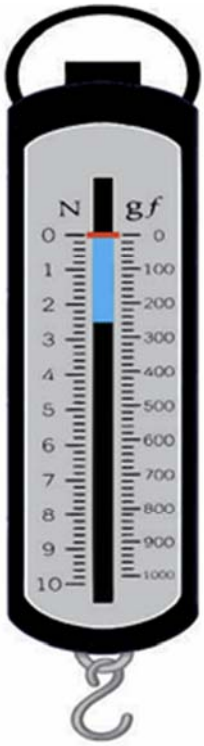

260 g

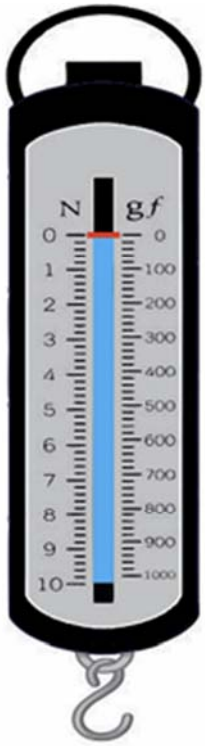

1,000+ g

© 15Worksheets.com