Name _____

Reading a Rain Gauge

Read the Rain Gauge and write correct reading.

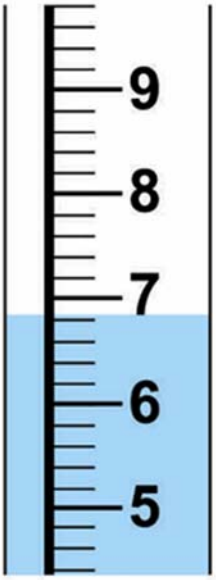

Reading : 6.8

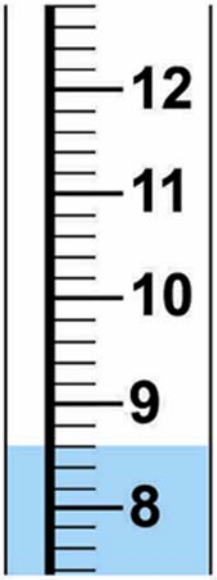

Reading : 8.6

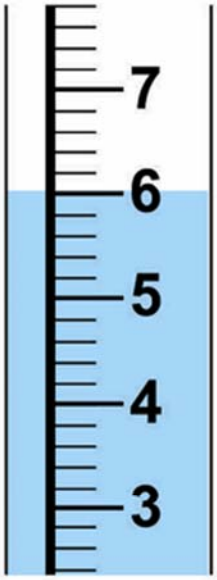

Reading : 6

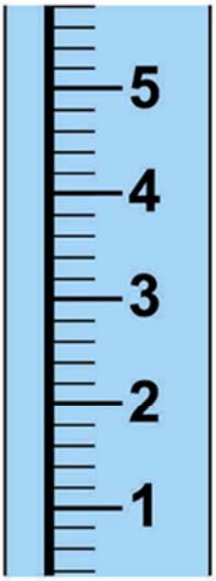

Reading : 5.8

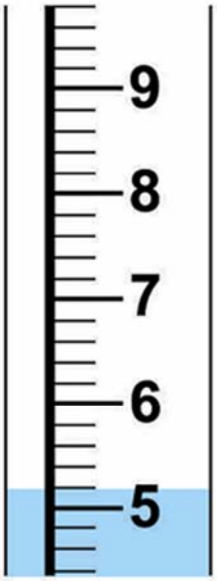

Reading : 5.2

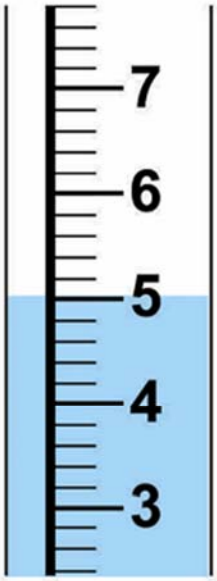

Reading : 5

© 15Worksheets.com