Name _____

Reading a Rain Gauge

Read the Rain Gauge and write correct reading.

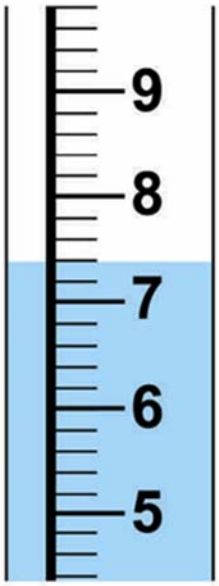

Reading : 7.4

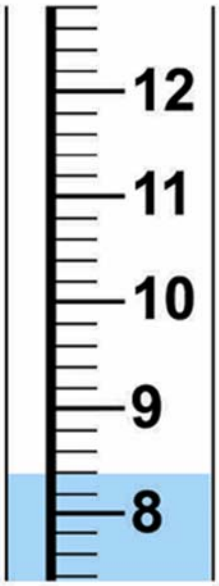

Reading : 8.4

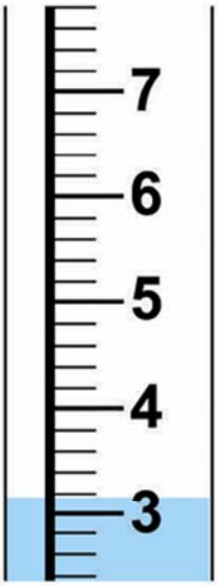

Reading : 3.2

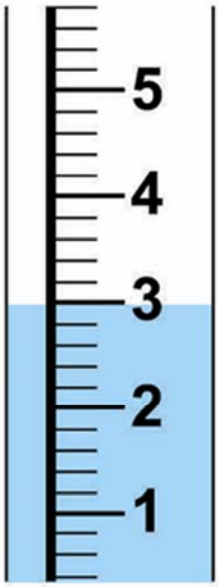

Reading : 3

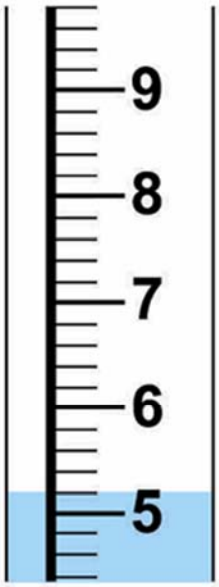

Reading : 5.2

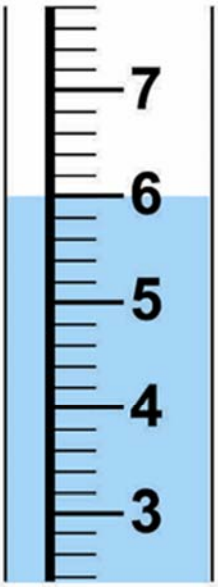

Reading : 6

© 15Worksheets.com