Name _____

Growing Rain Gauges Answer Key

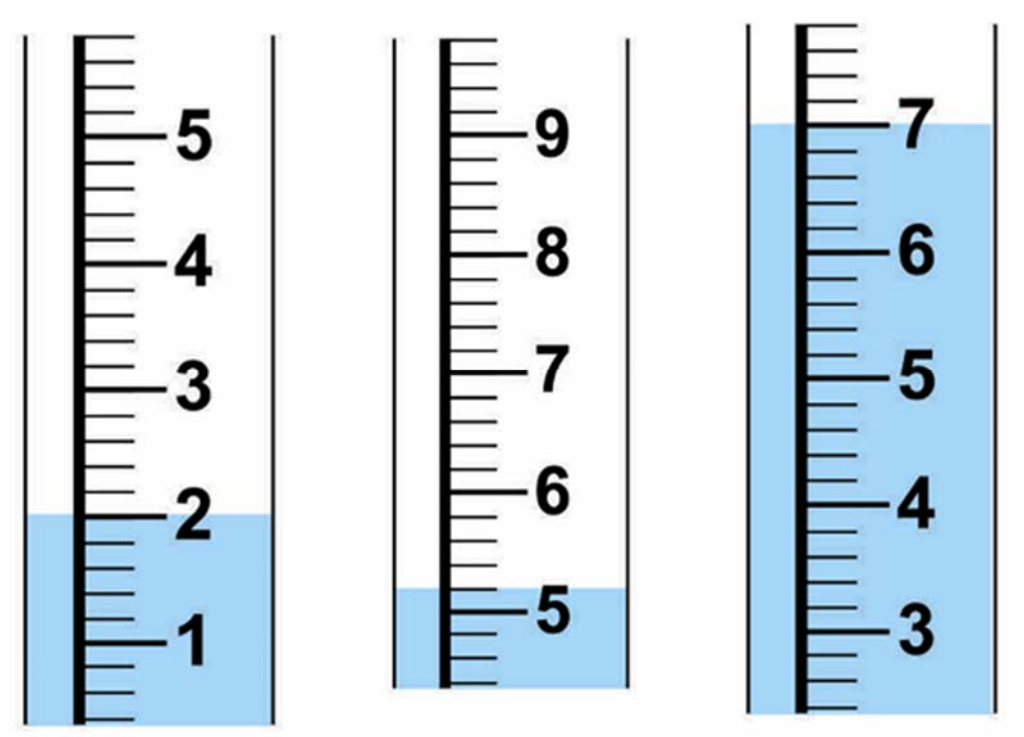

Place the letters in order from the highest to lowest volume of liquid.

A B C

High C, B, A Low

© 15Worksheets.com