Name _____

Reading a Rain Gauge

Read the Rain Gauge and write correct reading.

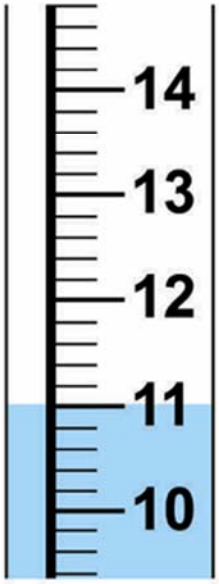

Reading : 11

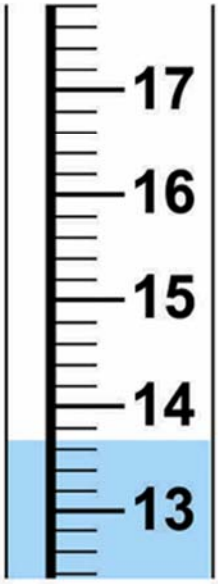

Reading : 13.7

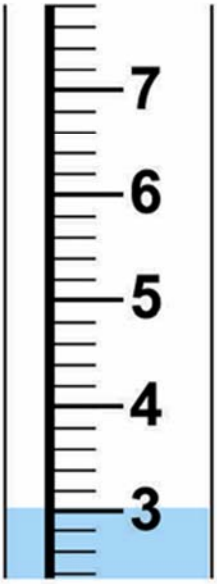

Reading : 3

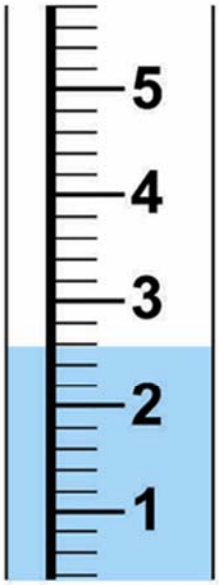

Reading : 2.6

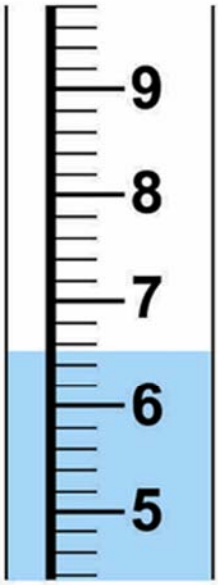

Reading : 6.5

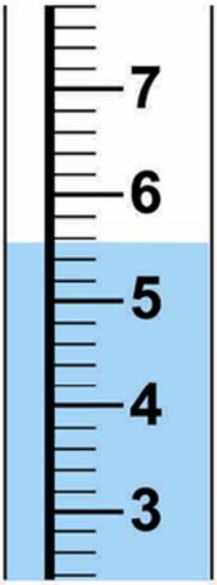

Reading : 5.6

© 15Worksheets.com