Name _____

# Reading a Rain Gauge

**Read the Rain Gauge and write correct reading.**

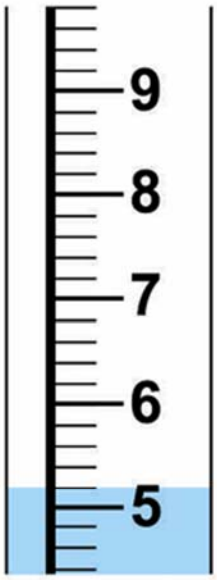


Reading : 5.2

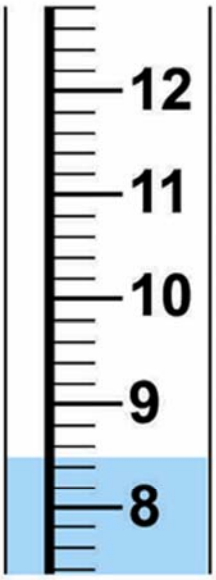


Reading : 8.5

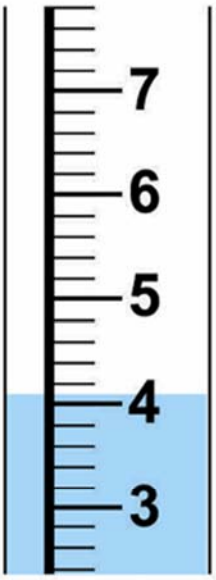


Reading : 4

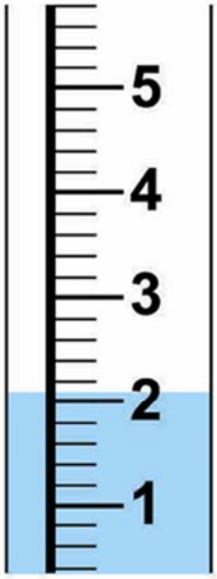


Reading : 2

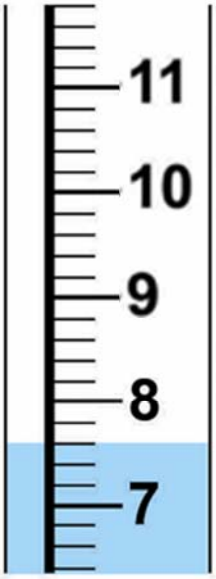


Reading : 7.6

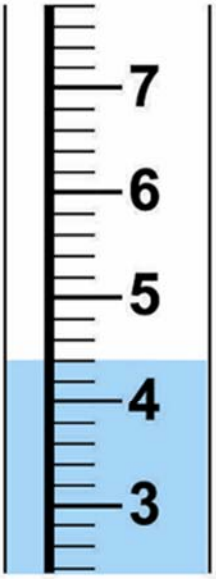


Reading : 4.2

© 15Worksheets.com