Name _____

Reading a Rain Gauge

Read the Rain Gauge and write correct reading.

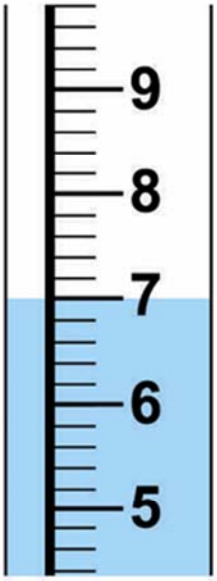

Reading : 7

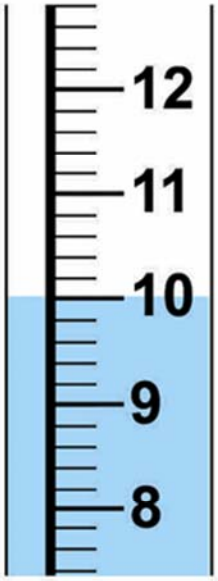

Reading : 10

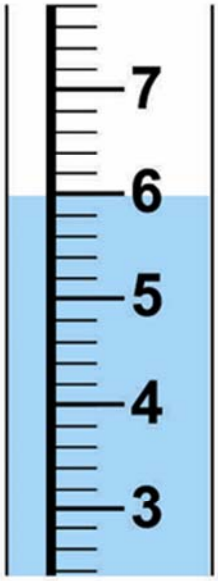

Reading : 6

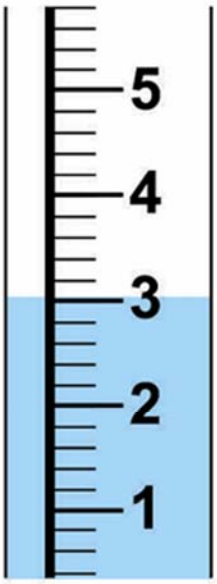

Reading : 3

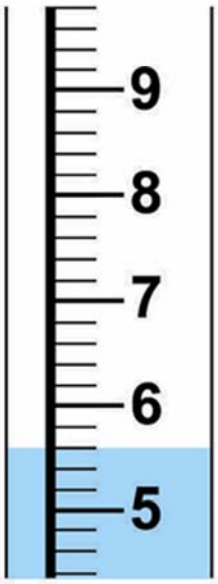

Reading : 5.6

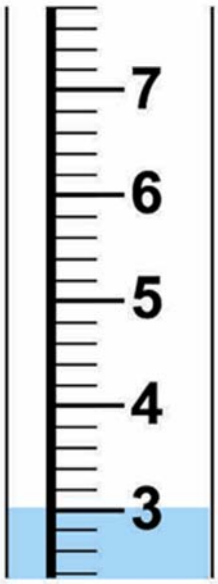

Reading : 3

© 15Worksheets.com