



Name _____

Reading a Rain Gauge

Read the Rain Gauge and write correct reading.




Reading : 9



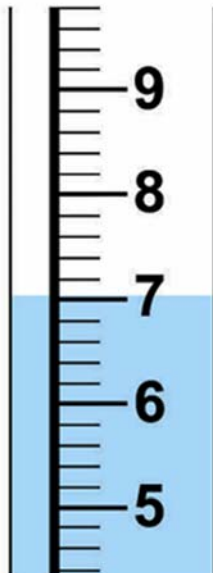
Reading : 10




Reading : 4



Reading : 3.6



Reading : 7



Reading : 7.6