Name _____

# Reading a Rain Gauge

**Read the Rain Gauge and write correct reading.**

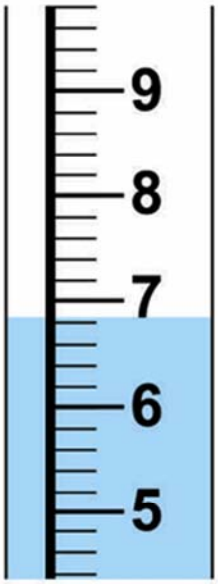


Reading : 6.8

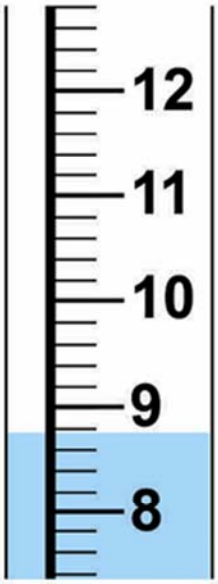


Reading : 8.8

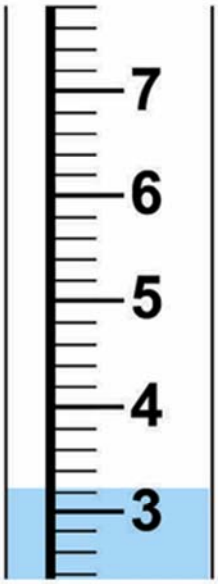


Reading : 3.2

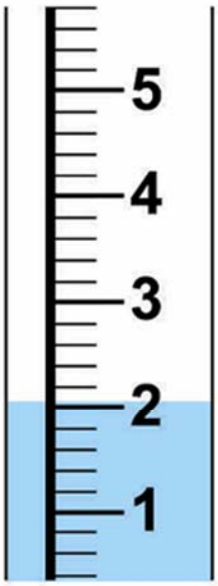


Reading : 2

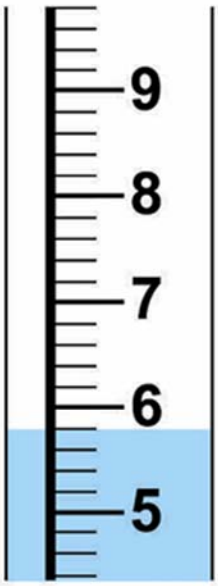


Reading : 5.8

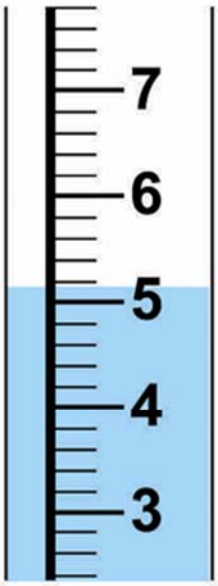


Reading : 5.2

© 15Worksheets.com