Name _____

Reading a Rain Gauge

Read the Rain Gauge and write correct reading.

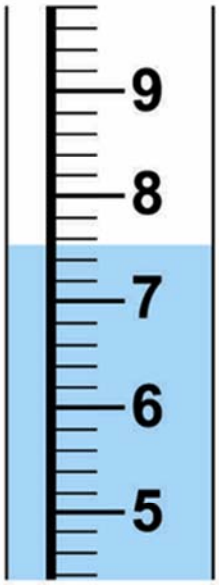

Reading : 7.5

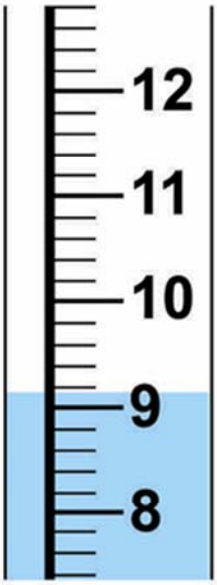

Reading : 9.1

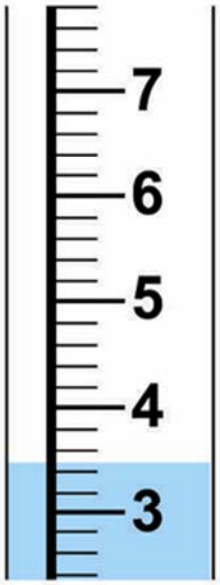

Reading : 3.5

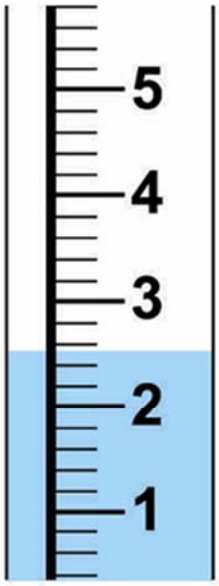

Reading : 2.5

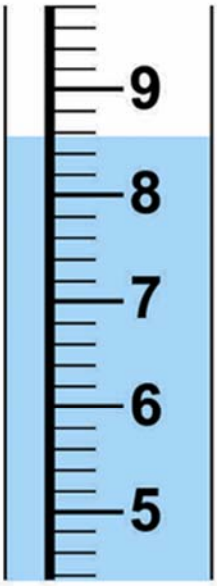

Reading : 8.6

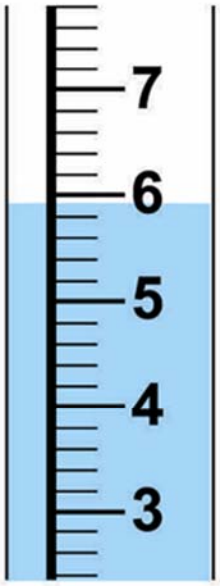

Reading : 5.9

© 15Worksheets.com