Name _____

Reading Spring Scales (Newtons) Answer Key

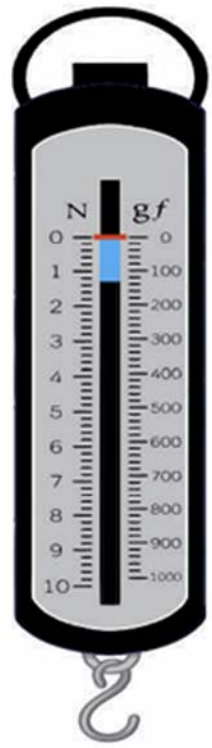

Read each spring scale and write the correct mass in Newtons.

1.2 N

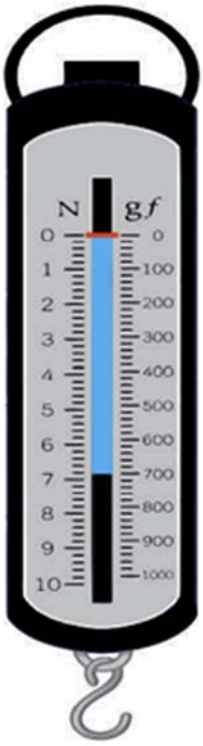

6.8 N

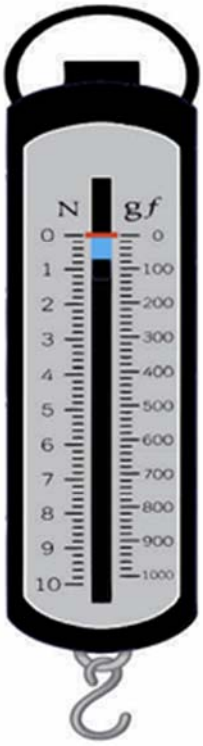

0.8 N

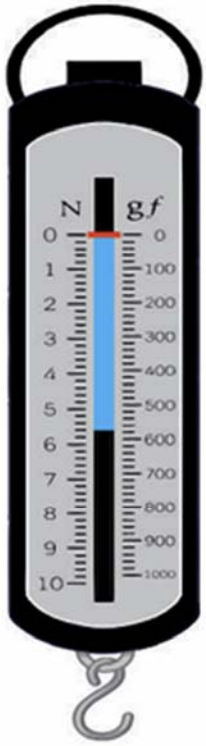

5.6 N

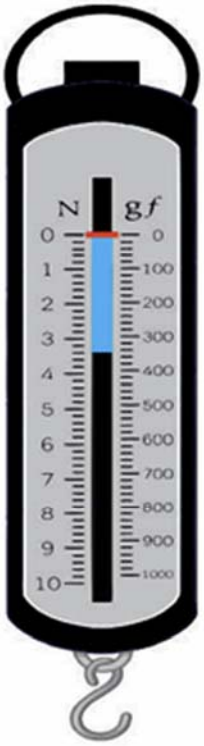

3.4 N

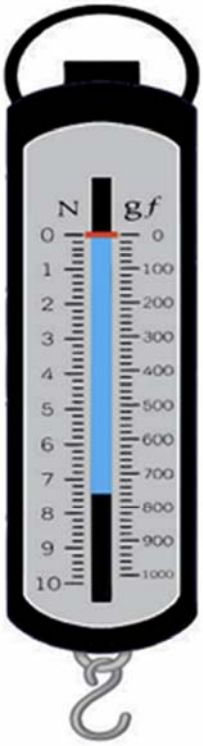

7.4 N

© 15Worksheets.com