Name _____

Reading a Rain Gauge

Read the Rain Gauge and write correct reading.

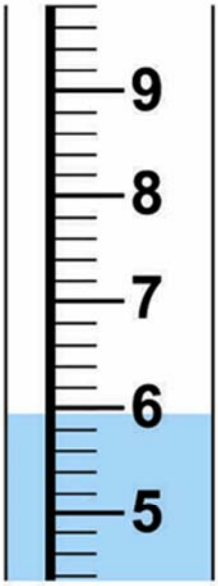

Reading : 6

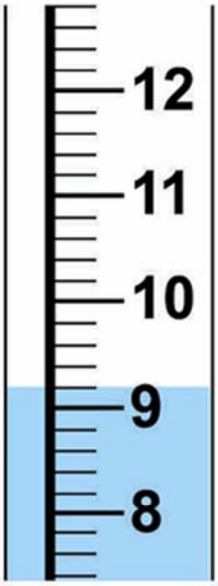

Reading : 9.2

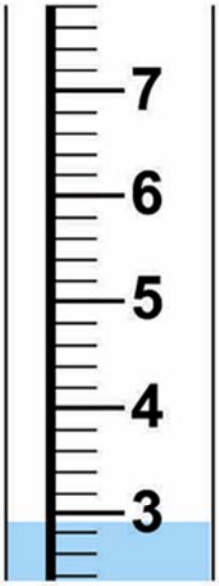

Reading : 2.9

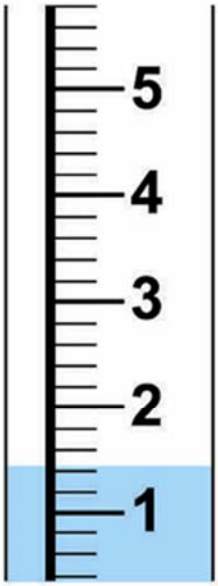

Reading : 1.4

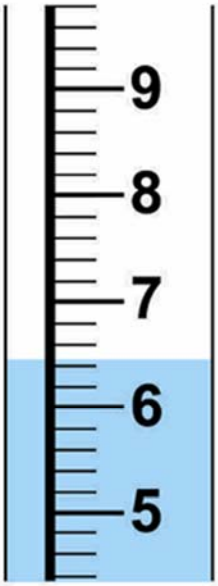

Reading : 6.4

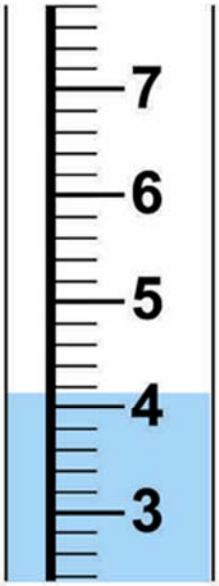

Reading : 4.1

© 15Worksheets.com