Name _____

Increasing and Decreasing patterns

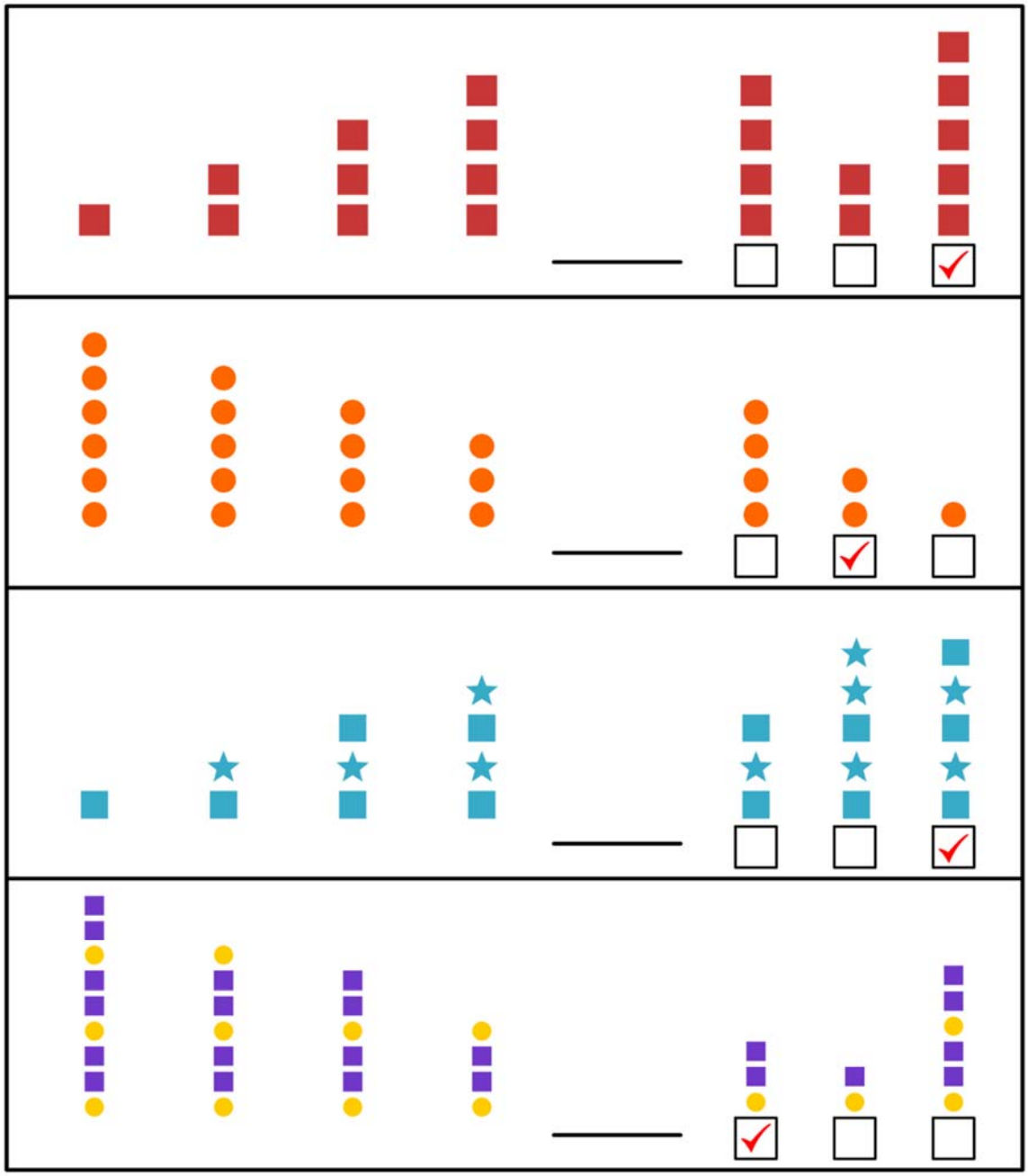

Choose the box that completes the pattern.

© 15Worksheets.com