ANSWERS

Worksheet 9 - Adding with Dots

Count the dots and add them

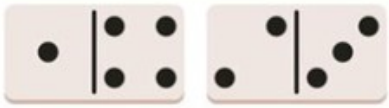

5 + 5 = 10

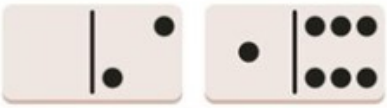

2 + 7 = 9

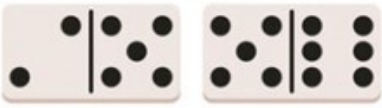

7 + 11 = 18

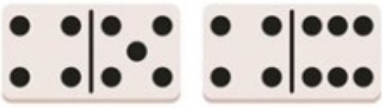

9 + 10 = 19

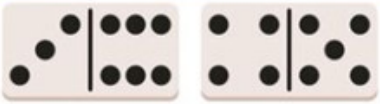

9 + 9 = 18

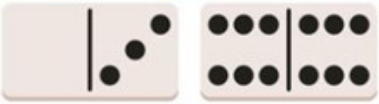

3 + 12 = 15

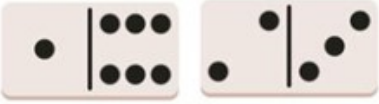

7 + 5 = 12

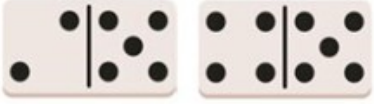

7 + 9 = 16

How Did You Do?

© 15Worksheets.com