Name _____

NAME: _____

WORKSHEET 9 - ADDITION SENTENCES

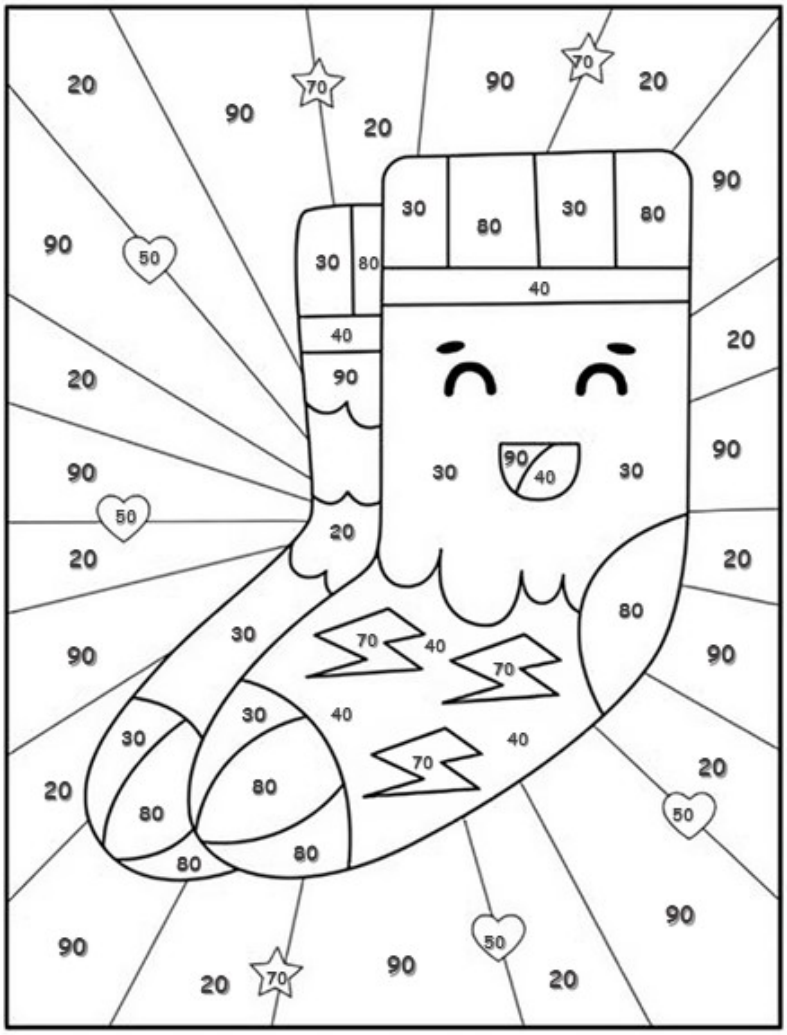

Add the whole tens and color according to the color code.

10+10= __	70+20= __	10+20= __	40+40= __	30+10= __	60+10= __	40+10= __
▲	▲	▲	▲	▲	▲	▲

HOW DID YOU DO? ☺ 😐 ☹