NAME: _____

WORKSHEET 8 - COUNTING MONEY

Count and add the total number of coins in each row. Then mark with an X whether the result is true or false.

	Money	Result	true	false
1	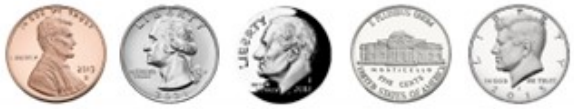	90 cents		
2	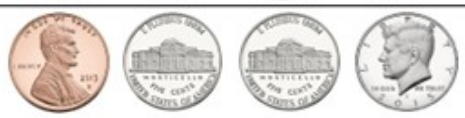	66 cents		
3	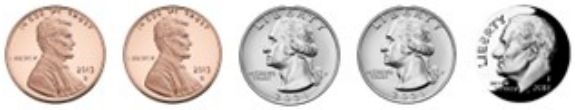	82 cents		
4	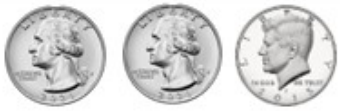	99 cents		
5	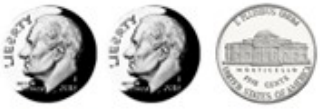	30 cents		
6	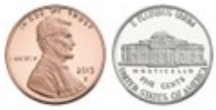	6 cents		
7	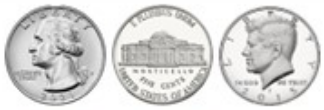	110 cents		
8	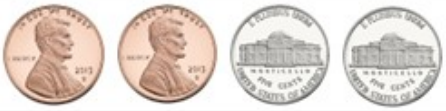	12 cents		
9	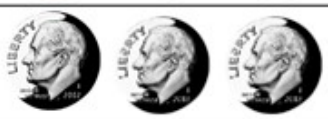	30 cents		

HOW DID YOU DO? ☺ 😐 ☹

© 15Worksheets.com