NAME: _____

WORKSHEET 6 - COUNTING MONEY

Count and add the total number of coins in each row.

1	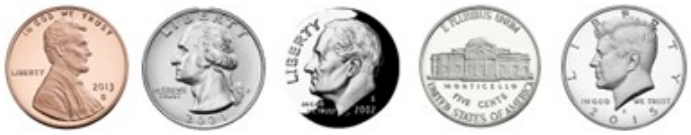	
2	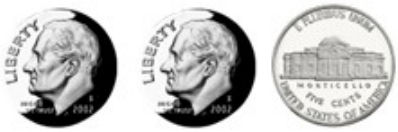	
3	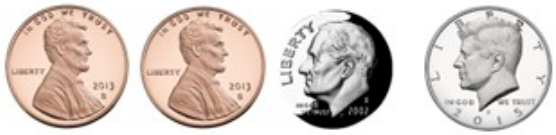	
4	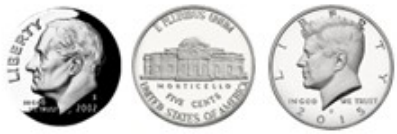	
5	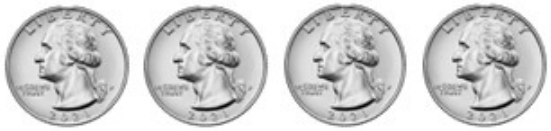	
6	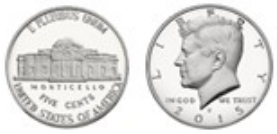	
7	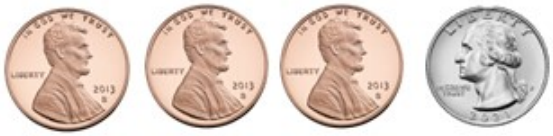	

HOW DID YOU DO? ☺ 😐 ☹

© 15Worksheets.com