Name _____

ANSWERS

WORKSHEET 2 - COMPARING COINS

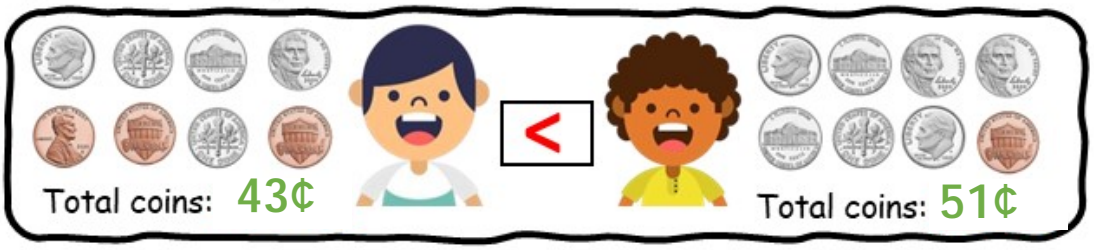

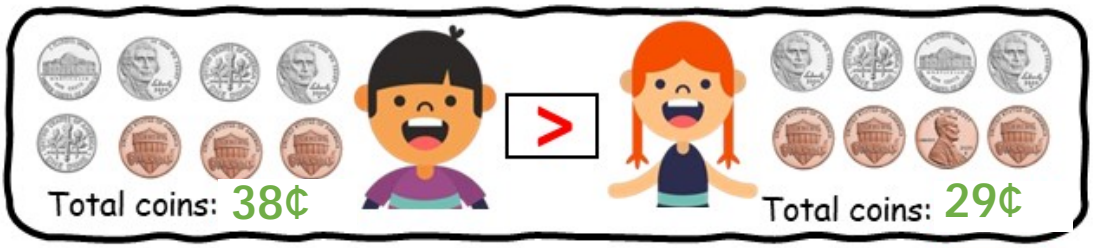

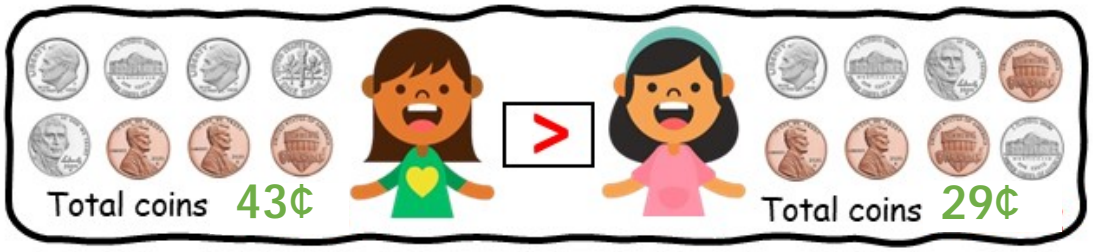

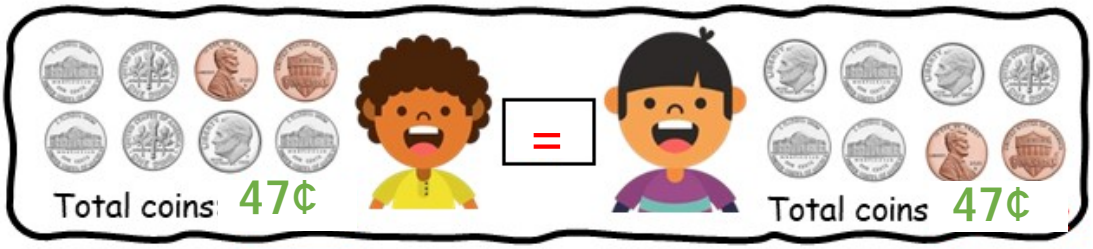

Help each child know who has the most coins. Place the greater than symbol and the total of each.

HOW DID YOU DO? ☺ 😐 ☹

© 15Worksheets.com