NAME: _____

WORKSHEET 15 - COUNTING MONEY

Count the Half Dollar. Calculate the amounts in cents.

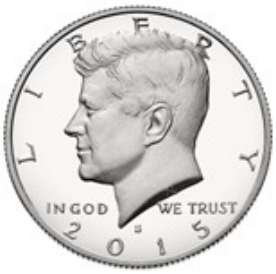

Front

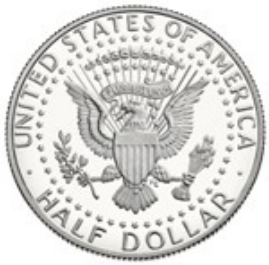

Back

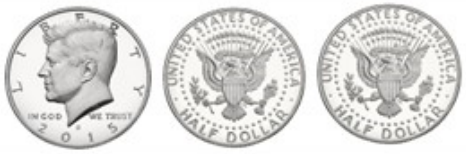	=	____ ¢
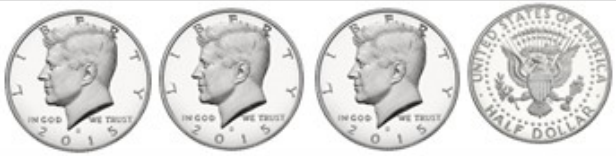	=	____ ¢
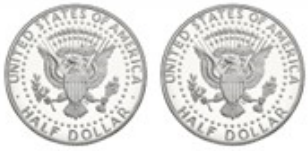	=	____ ¢
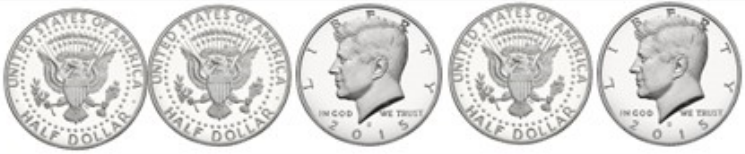	=	____ ¢
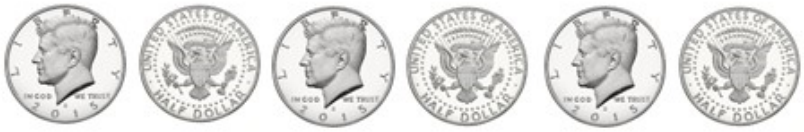	=	____ ¢

HOW DID YOU DO? ☺ 😐 ☹

© 15Worksheets.com