ANSWERS

Worksheet 11 - Adding with Dots

Count the apples and add them.

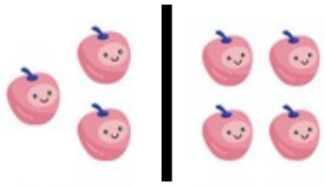

3 + 4 = 7

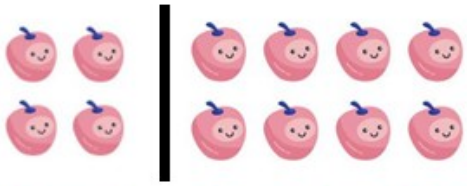

4 + 8 = 12

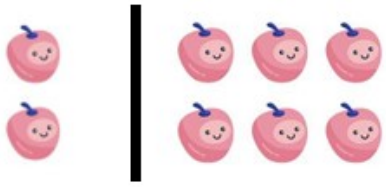

2 + 6 = 8

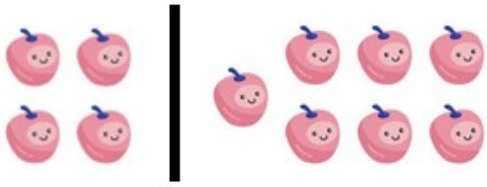

4 + 7 = 11

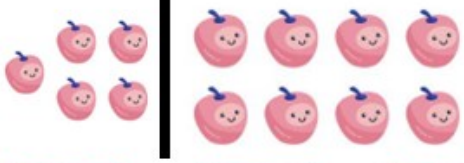

5 + 8 = 13

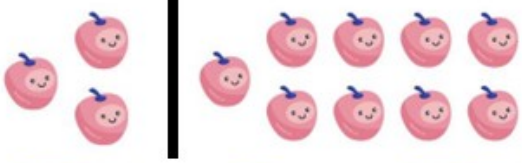

3 + 9 = 12

How Did You Do? ☺ 😐 ☹

© 15Worksheets.com