Name _____

NAME: _____

SCHOOL SUPPLIES WORKSHEET: ESTIMATING MONEY

Round the cost of the following items to the nearest dollar.

A) 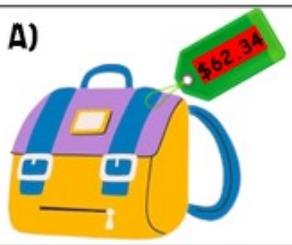	answer _____
B) 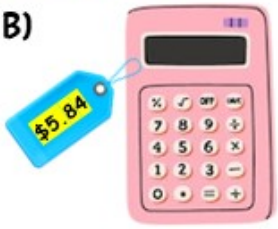	answer _____
C) 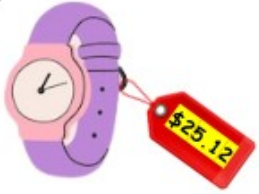	answer _____
D) 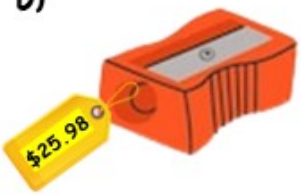	answer _____
E) 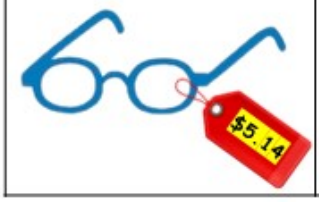	answer _____

F) 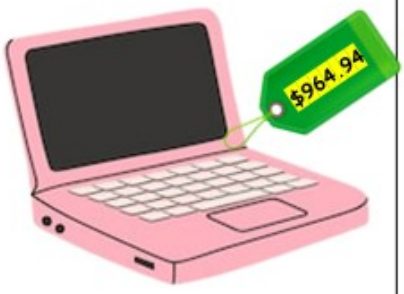	answer _____
G) 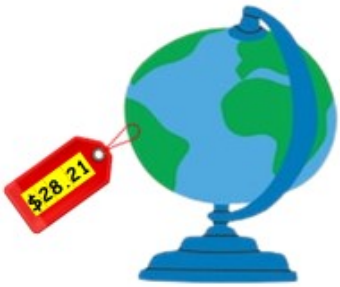	answer _____

HOW DID YOU DO? ☺ 😐 ☹

© 15Worksheets.com