Name _____

# Visual Fractions

Write the fraction that each dot represent on the number line.

1) 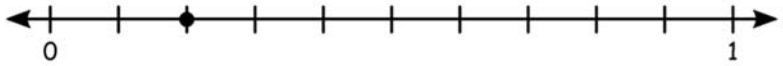


$\frac{1}{10}$

2) 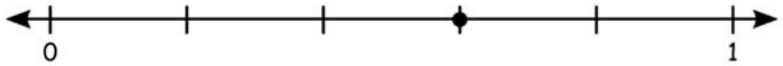


$\frac{3}{5}$

3) 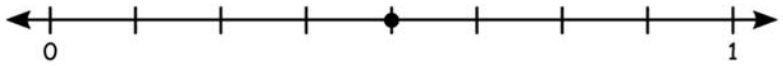


$\frac{4}{8}$

4) 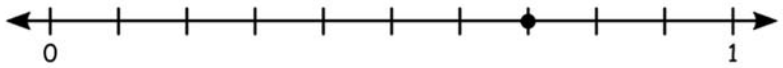


$\frac{7}{10}$

5) 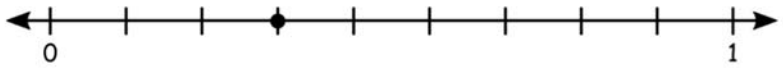


$\frac{3}{9}$

6) 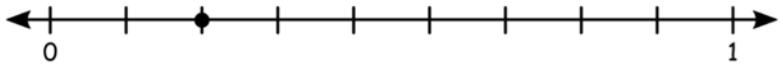


$\frac{2}{9}$

7) 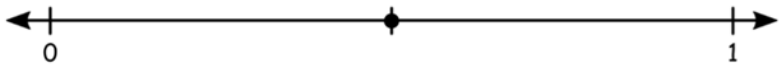


$\frac{1}{2}$

8) 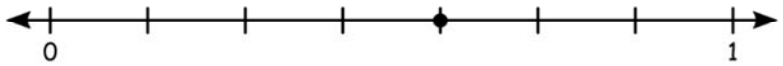


$\frac{4}{7}$

9) 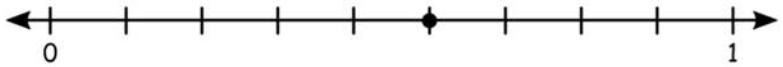


$\frac{5}{9}$

© 15Worksheets.com