Name _____

LET'S MEASURE

Color and count the correct number of paper clips to show how tall the object is.

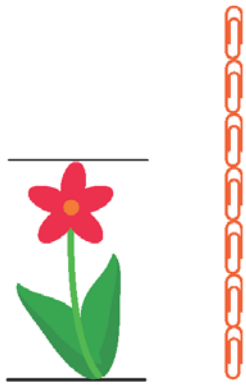

The flower is ___4___ paperclips tall.

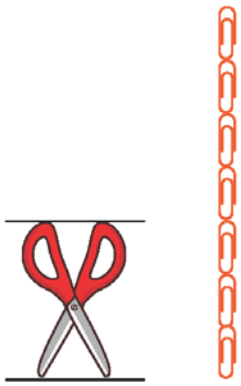

The scissor is ___3___ paperclips tall.

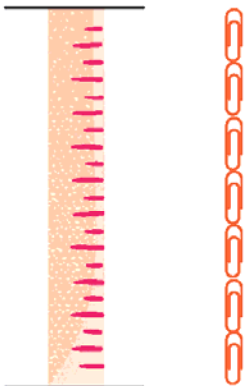

The ruler is ___7___ paperclips tall.

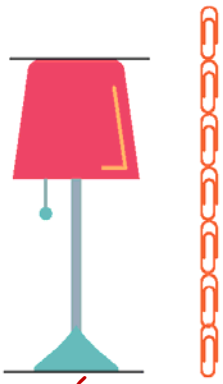

The lamp is ___6___ paperclips tall.

© 15Worksheets.com