Name _____

Graduated Cylinders

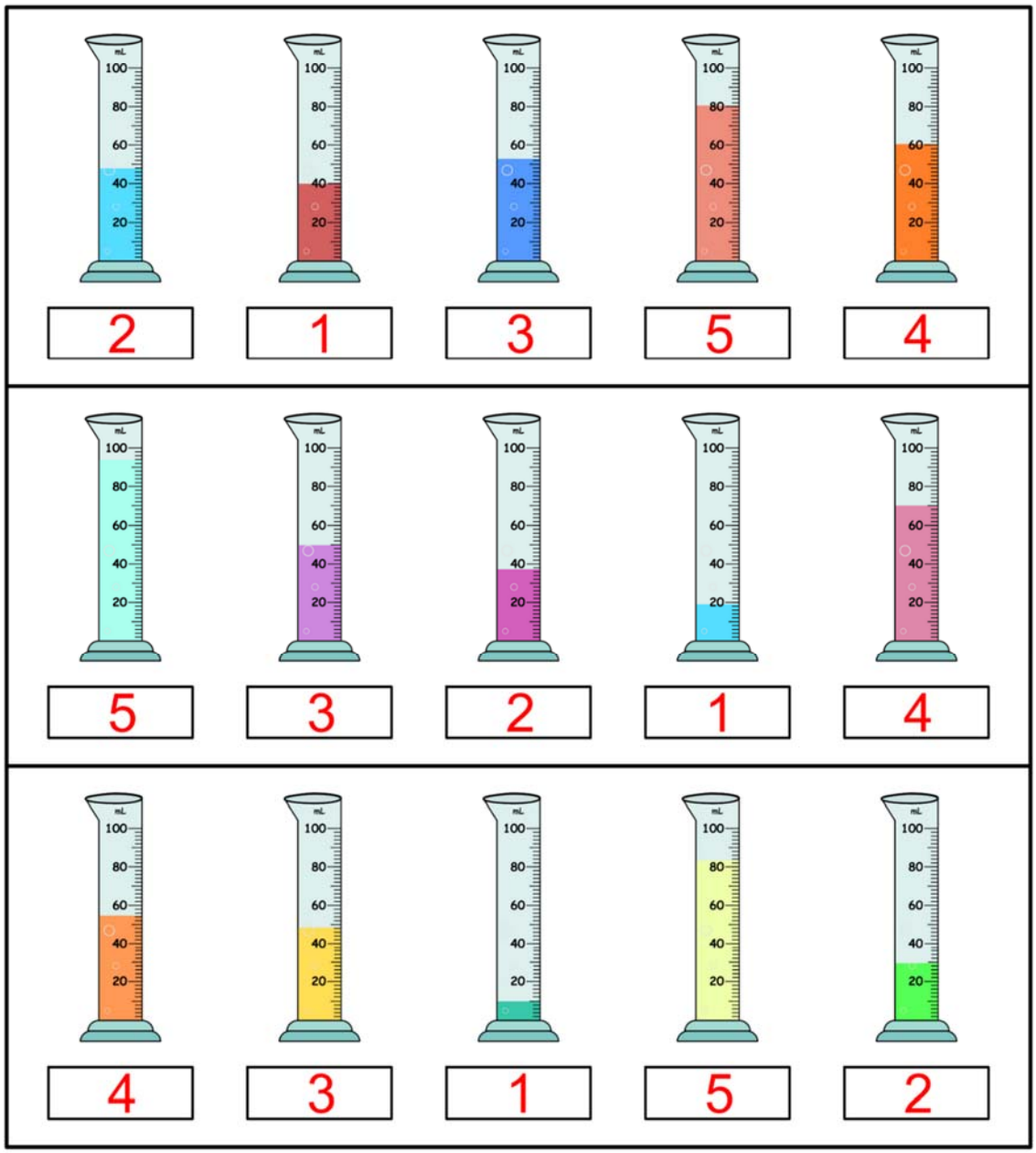

Order the reading of graduated cylinder from least to greatest (1 to 5)

© 15Worksheets.com