Name _____

Reading Tape

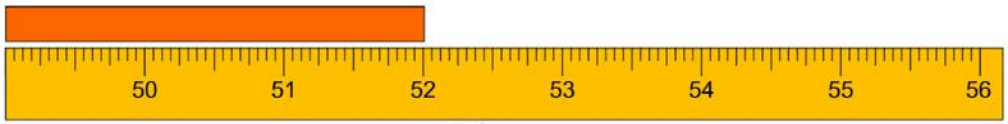

Measure the length of each bar and write the value in feet and inches.

Length = 52 inches

1 foot = 12 inches

4 feet
12 | 52
48
4 inches

__4__ feet __4__ inches

1)

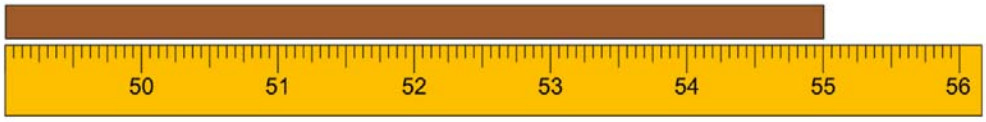

__4__ feet __7__ inches

2)

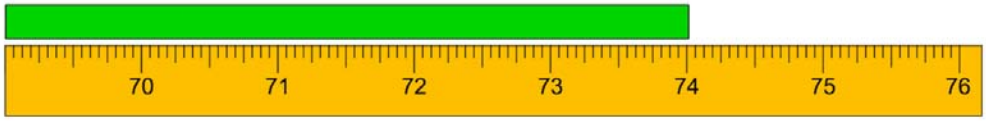

__6__ feet __2__ inches

3)

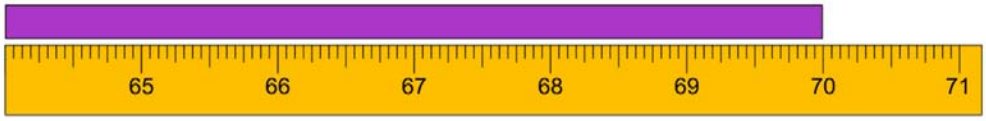

__5__ feet __10__ inches

4)

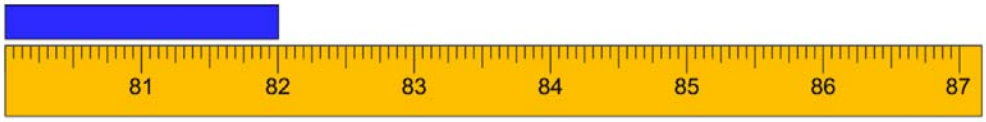

__6__ feet __10__ inches

5)

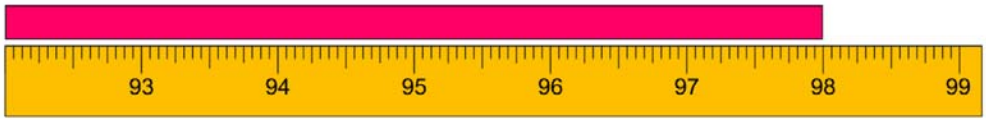

__8__ feet __2__ inches

© 15Worksheets.com